# Add Single Digit Numbers - Add 8

Name _____ Date _____

## How many balls?

Count the number of balls in each group and write the sum.

1

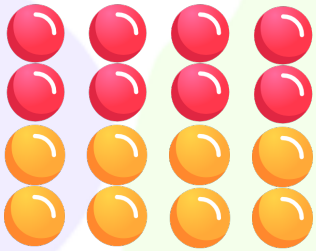

_____ + _____ = ☐

2

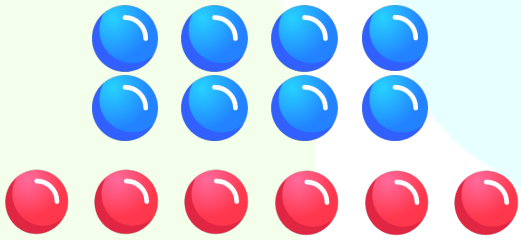

_____ + _____ = ☐

3

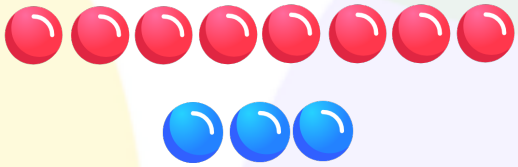

_____ + _____ = ☐

4

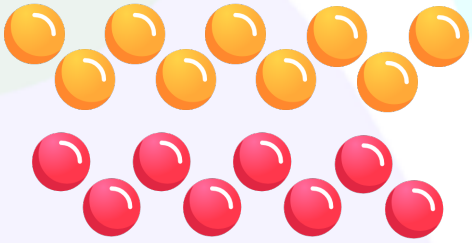

_____ + _____ = ☐

5

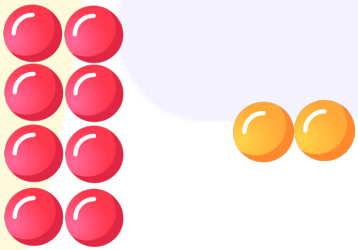

_____ + _____ = ☐

6

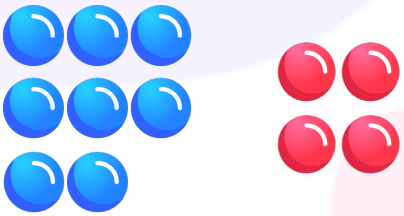

_____ + _____ = ☐

Download the Curriculum-based **INFIQ** Digital Workbook from the App Store for **UNLIMITED QUESTIONS**

www.infiq.app
INFINITE QUIZZES