Add Single Digit Numbers - Add 8

Name _____ Date _____

Complete the addition sentence

Count the number of mushrooms in each group and complete the addition sentence.

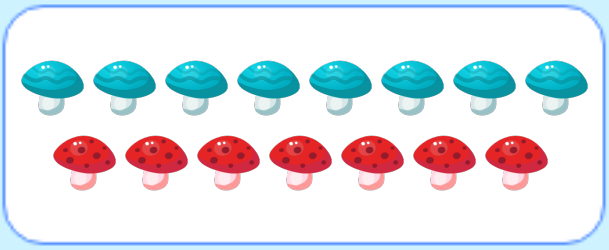

_____ + _____ = _____

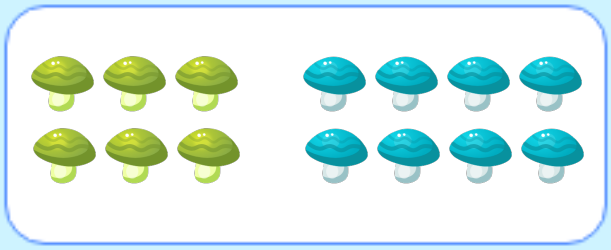

_____ + _____ = _____

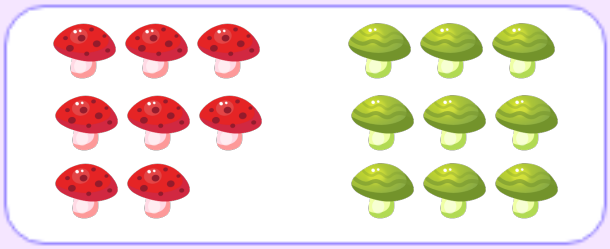

_____ + _____ = _____

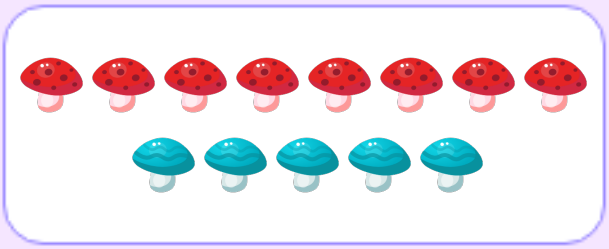

_____ + _____ = _____

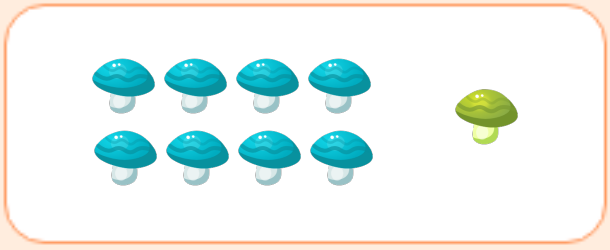

_____ + _____ = _____

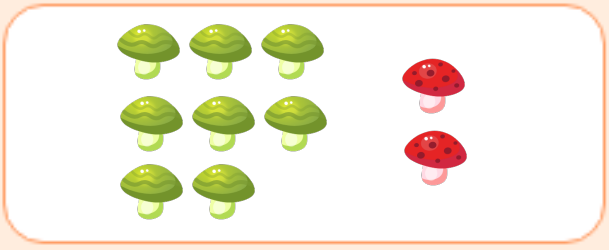

_____ + _____ = _____

Download the Curriculum-based **INFIQ** Digital Workbook from the App Store for **UNLIMITED QUESTIONS**

www.infiq.app
INFINITE QUIZZES