Counting & Number Patterns - Counting up to 20

Name _____ Date _____

Which group has more?

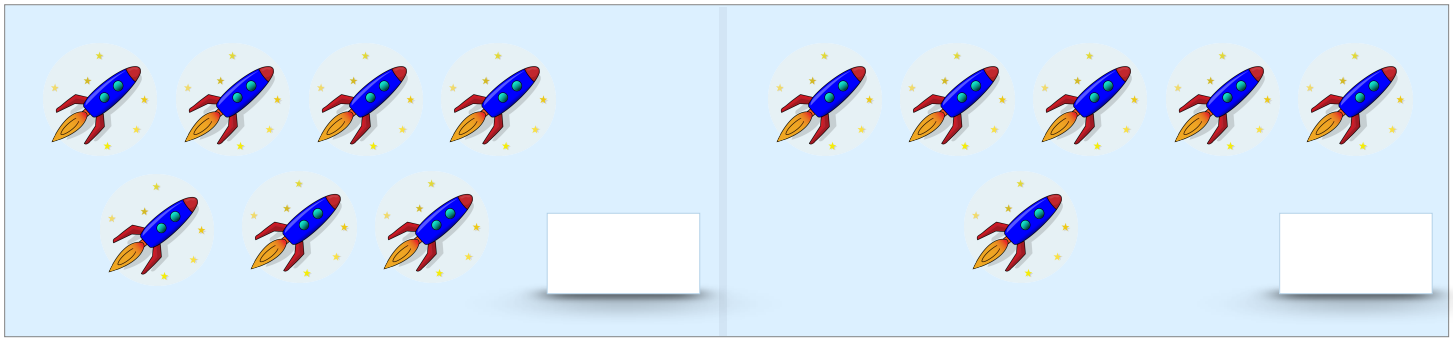

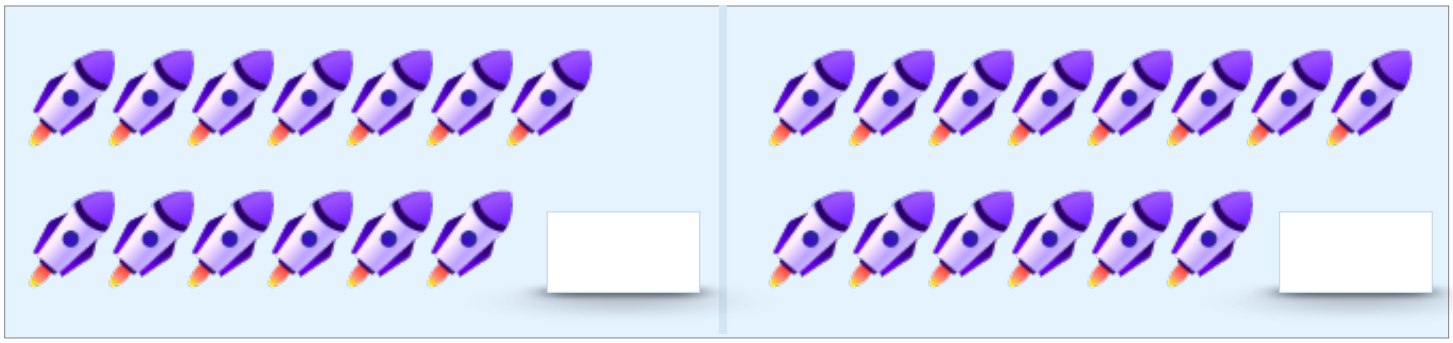

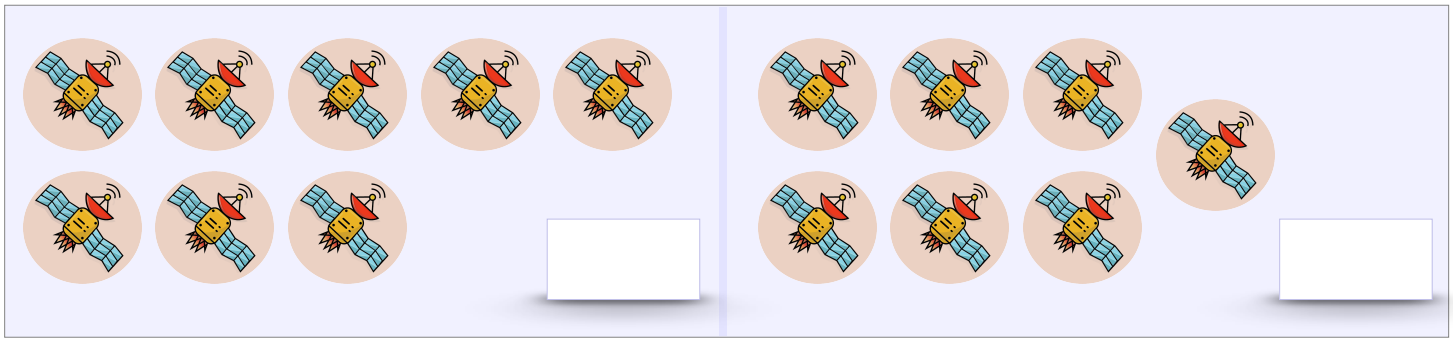

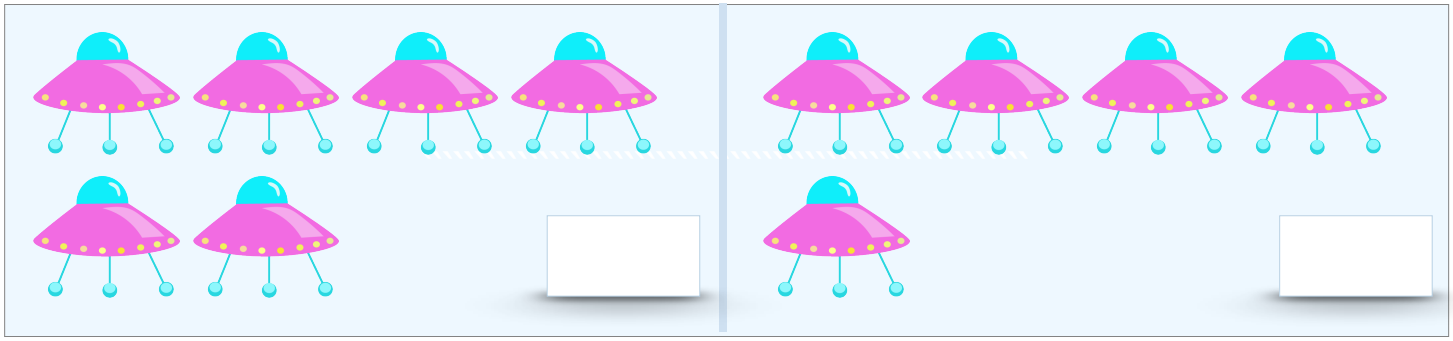

Write the number of objects in each group and circle the group that has more in a set.

Download the Curriculum-based **INFIQ** Digital Workbook from the App Store for **UNLIMITED QUESTIONS**