Counting & Number Patterns - Counting up to 20

Name _____ Date _____

Count and complete the sentence.

Which group has 16 bars? Group _____ has 16 popsicles.

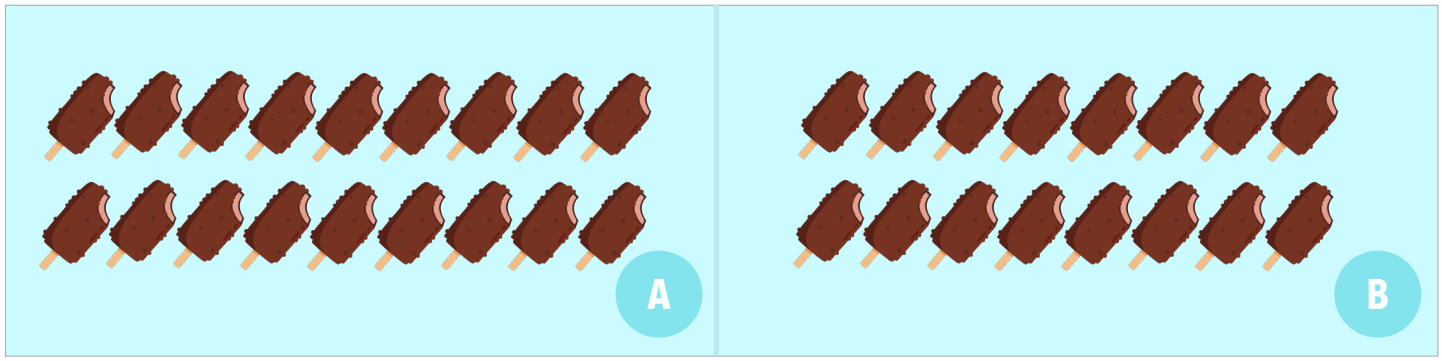

Which group has 17 butterflies? Group _____ has 17 butterflies.

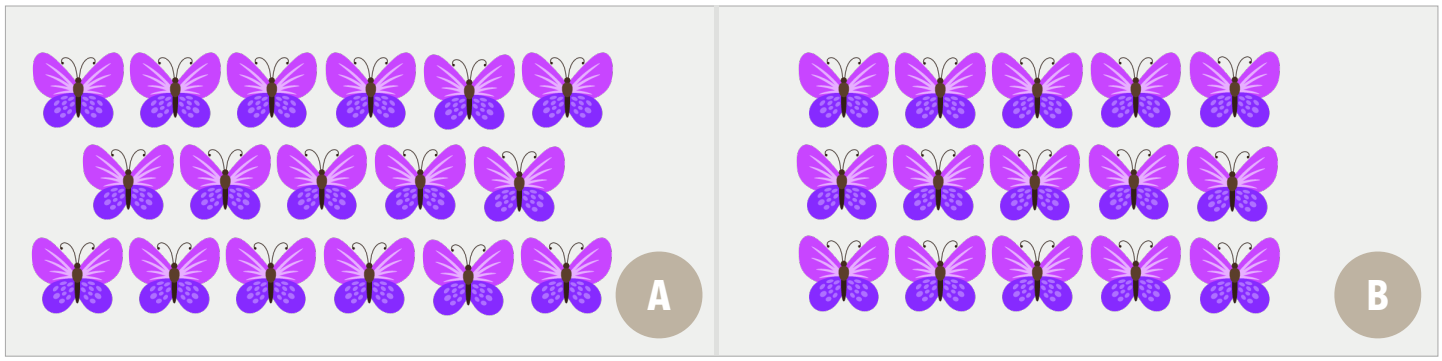

Which group has 15 cars? Group _____ has 15 cars.

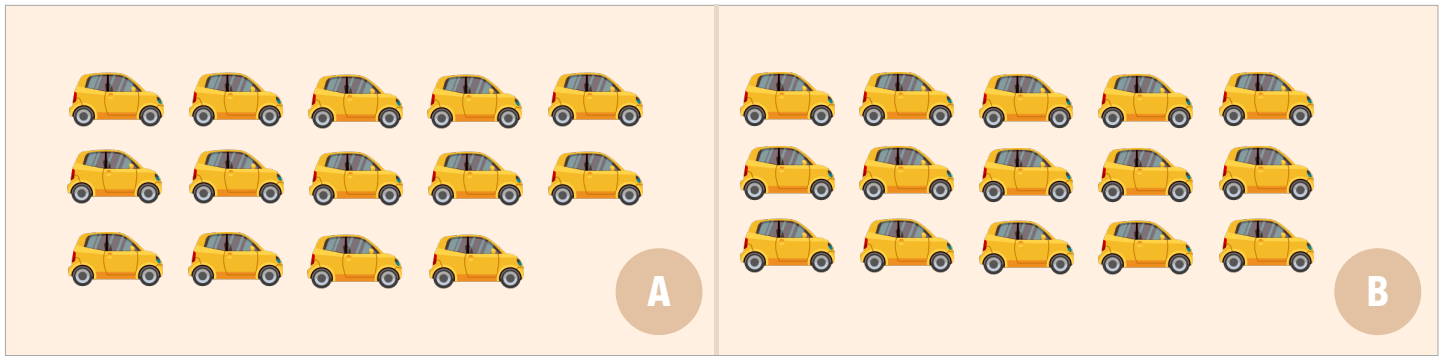

Download the Curriculum-based **INFIQ** Digital Workbook from the App Store for **UNLIMITED QUESTIONS**

www.infiq.education
INFINITE QUIZZES