Counting & Number Patterns - Skip Count By 10s

Name _____ Date _____

Count by 10s and write how many stars are there in all?

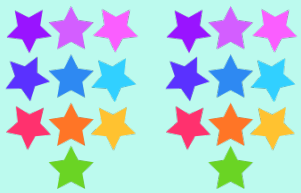

stars

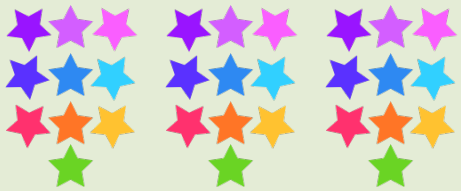

stars

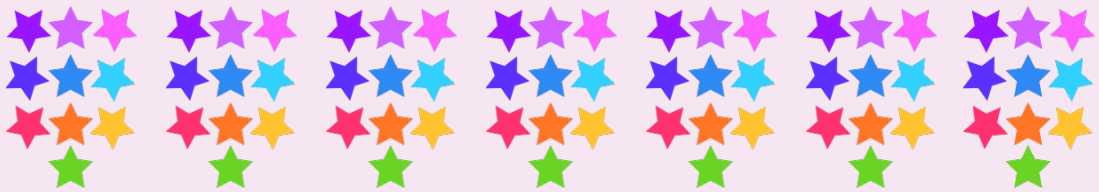

stars

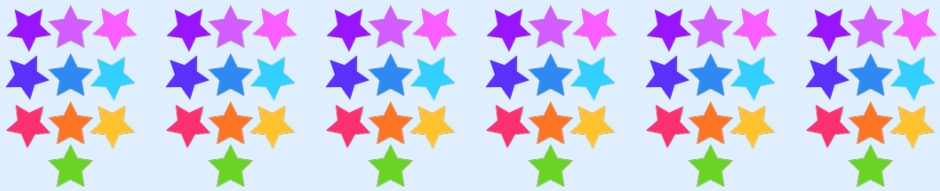

stars

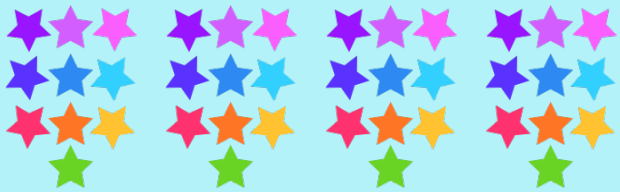

stars

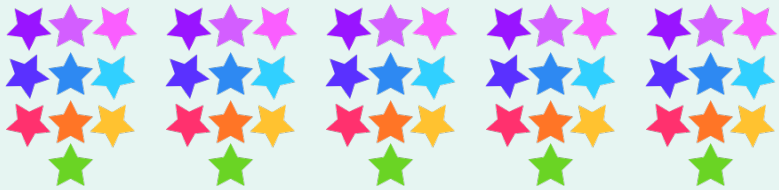

stars

Download the Curriculum-based **INFIQ** Digital Workbook from the App Store for **UNLIMITED QUESTIONS**

www.infiq.education
INFINITE QUIZZES