Counting & Number Patterns - Skip Count By 10s

Name _____ Date _____

Count by 10s and write how many hammers are there in all?

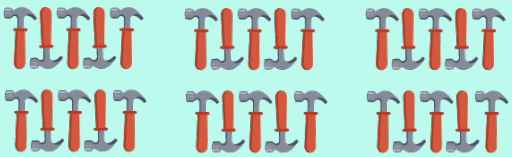

hammers

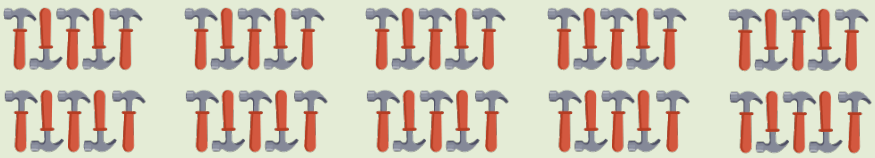

hammers

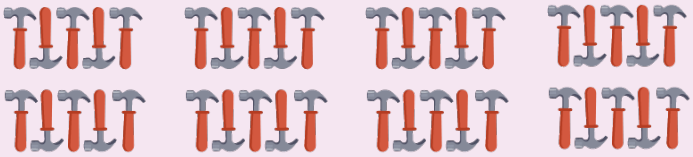

hammers

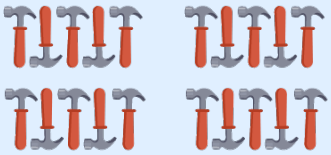

hammers

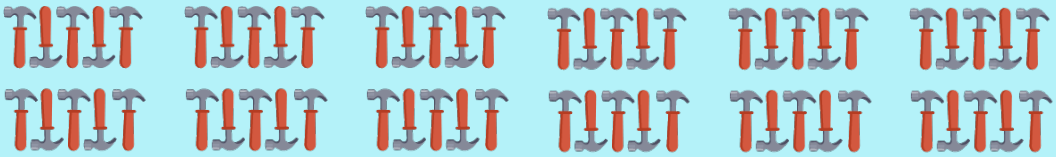

hammers

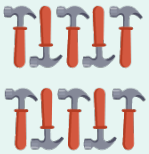

hammers

Download the Curriculum-based **INFIQ** Digital Workbook from the App Store for **UNLIMITED QUESTIONS**

www.infiq.education
INFINITE QUIZZES