MATH WORKBOOK

INFIQ
Infinite Quizzes

*Because Math Needs Practice*

*Also available,*
*Comprehensive*
*Digital Math Workbook*
*For Grades 1-5*

*A lot more curriculum-based worksheets at www.infiq.education*

# Grade 01

# Counting & Number Patterns

## Skip Counting by 10s – using models

# Counting & Number Patterns - Skip Count By 10s

Name _____ Date _____

## Count by 10s and write how many trees are there in all?

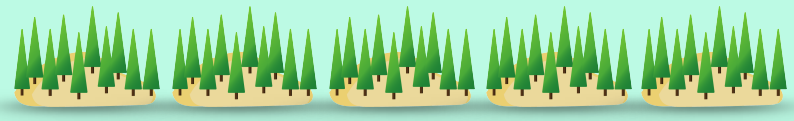

trees

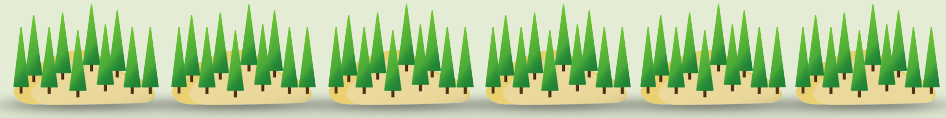

trees

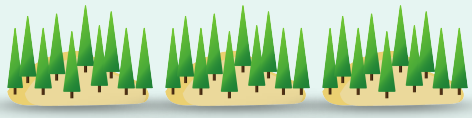

trees

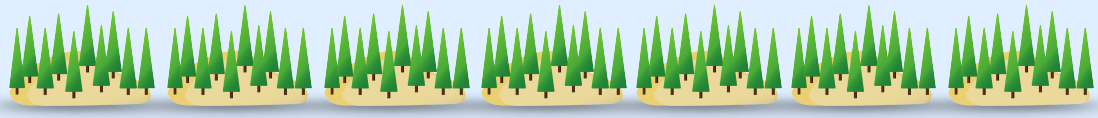

trees

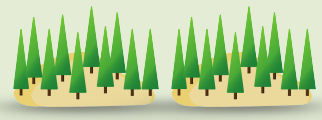

trees

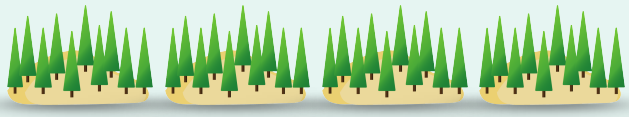

trees

Download the Curriculum-based **INFIQ** Digital Workbook from the App Store for **UNLIMITED QUESTIONS**

www.infiq.education
INFINITE QUIZZES

# Counting & Number Patterns - Skip Count By 10s

Name _____ Date _____

## Count by 10s and write how many balls are there in all?

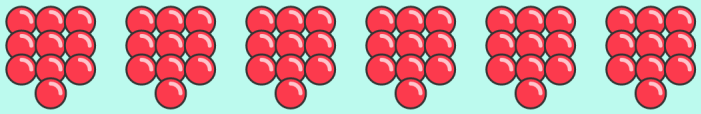

balls

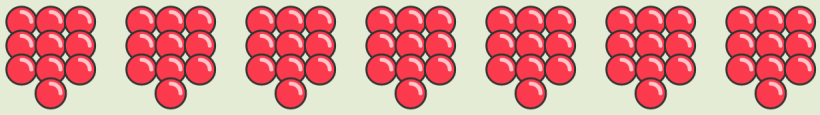

balls

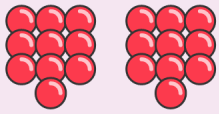

balls

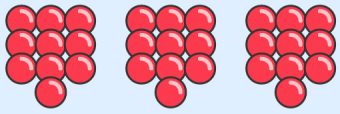

balls

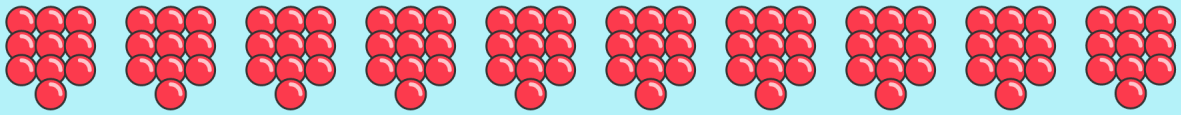

balls

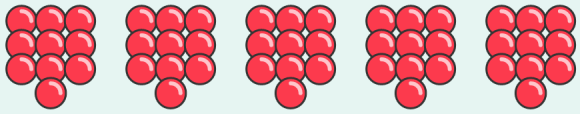

balls

Download the Curriculum-based **INFIQ** Digital Workbook from the App Store for **UNLIMITED QUESTIONS**

www.infiq.education
INFINITE QUIZZES

# Counting & Number Patterns - Skip Count By 10s

Name _____ Date _____

## Count by 10s and write how many cookies are there in all?

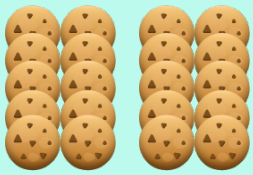

cookies

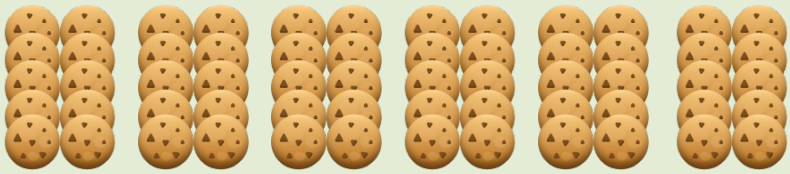

cookies

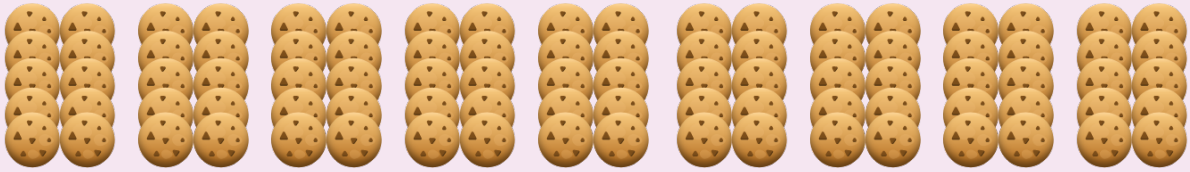

cookies

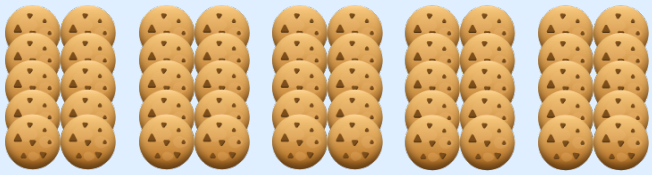

cookies

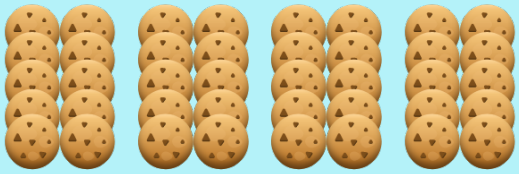

cookies

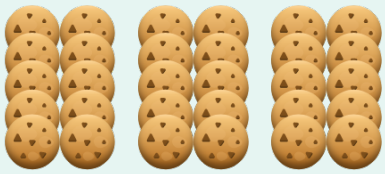

cookies

Download the Curriculum-based **INFIQ** Digital Workbook from the App Store for **UNLIMITED QUESTIONS**

www.infiq.education
INFINITE QUIZZES

# Counting & Number Patterns - Skip Count By 10s

Name _____ Date _____

## Count by 10s and write how many tomatoes are there in all?

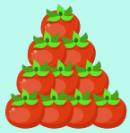

_____ tomatoes

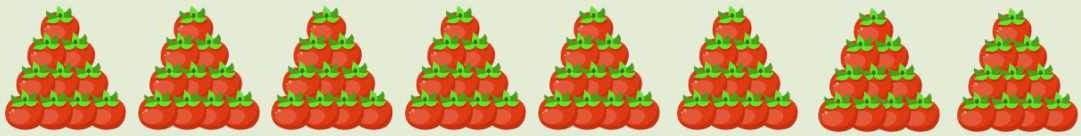

_____ tomatoes

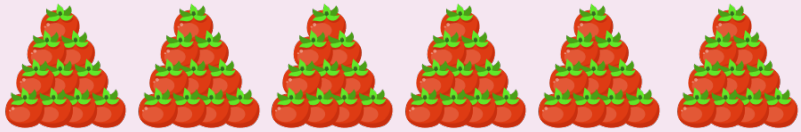

_____ tomatoes

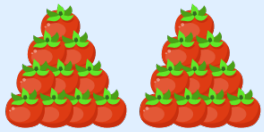

_____ tomatoes

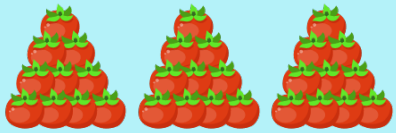

_____ tomatoes

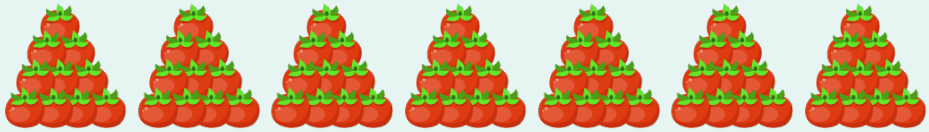

_____ tomatoes

Download the Curriculum-based **INFIQ** Digital Workbook from the App Store for **UNLIMITED QUESTIONS**

www.infiq.education
INFINITE QUIZZES

# Counting & Number Patterns - Skip Count By 10s

Name _____ Date _____

## Count by 10s and write how many wrenches are there in all?

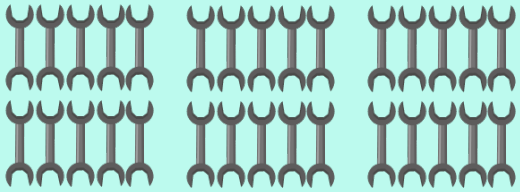

wrenches

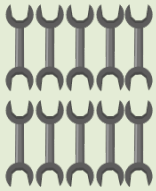

wrenches

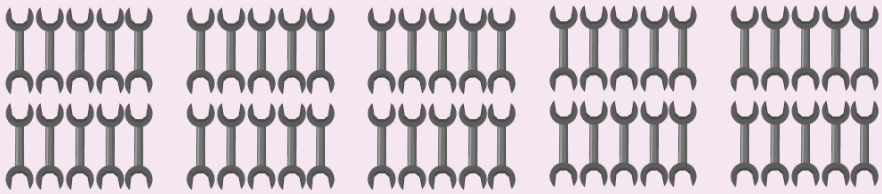

wrenches

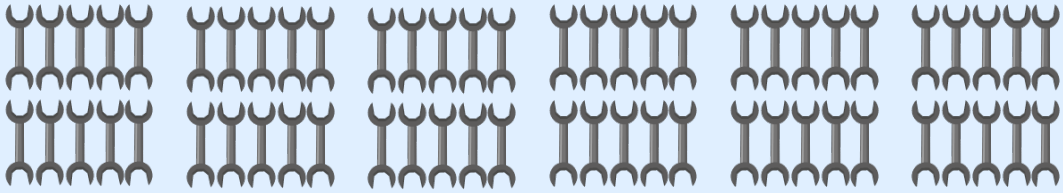

wrenches

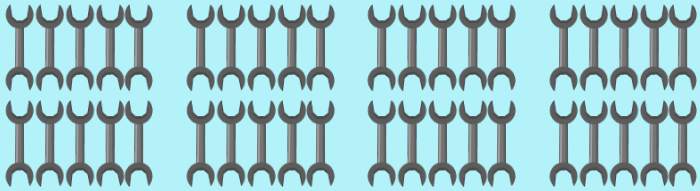

wrenches

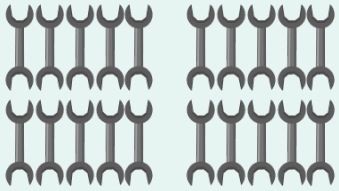

wrenches

Download the Curriculum-based **INFIQ** Digital Workbook from the App Store for **UNLIMITED QUESTIONS**

www.infiq.education
INFINITE QUIZZES

# Counting & Number Patterns - Skip Count By 10s

Name _____ Date _____

## Count by 10s and write how many crayons are there in all?

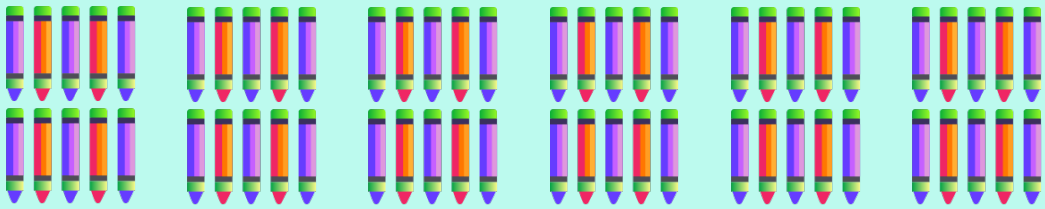

crayons

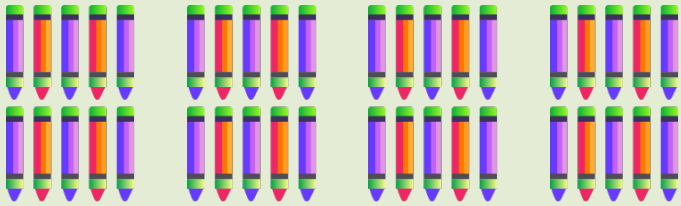

crayons

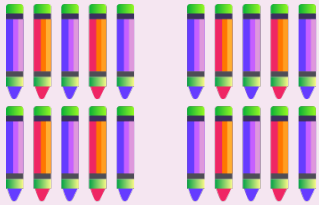

crayons

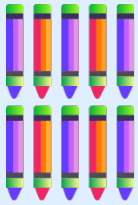

crayons

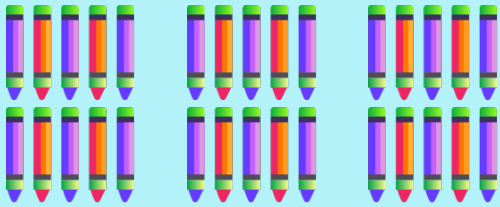

crayons

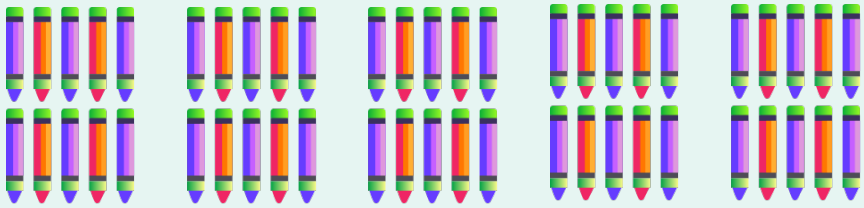

crayons

Download the Curriculum-based **INFIQ** Digital Workbook from the App Store for **UNLIMITED QUESTIONS**

www.infiq.education
INFINITE QUIZZES

# Counting & Number Patterns - Skip Count By 10s

Name _____ Date _____

## Count by 10s and write how many hammers are there in all?

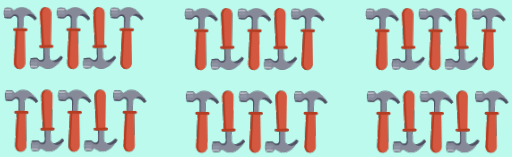

hammers

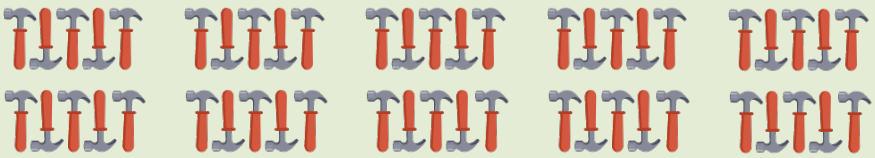

hammers

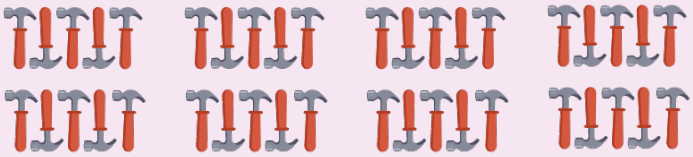

hammers

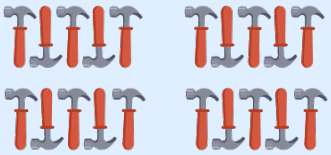

hammers

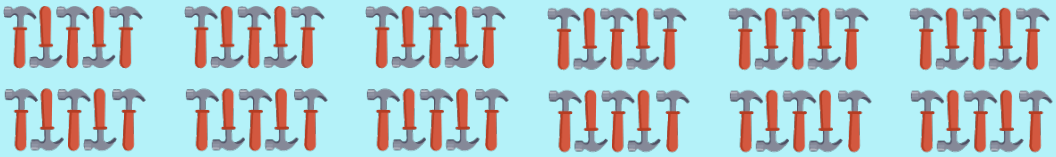

hammers

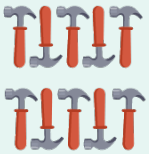

hammers

Download the Curriculum-based **INFIQ** Digital Workbook from the App Store for **UNLIMITED QUESTIONS**

www.infiq.education
INFINITE QUIZZES

# Counting & Number Patterns - Skip Count By 10s

Name _____ Date _____

## Count by 10s and write how many smoothies are there in all?

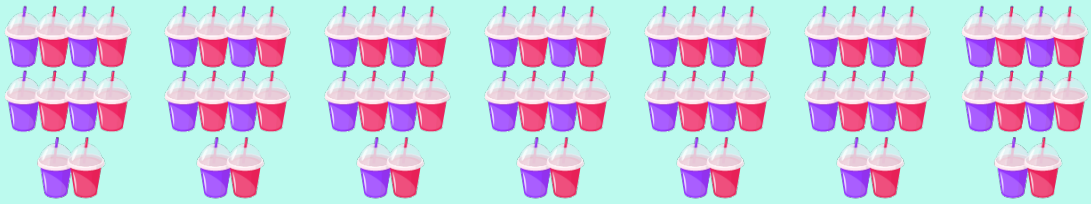

smoothies

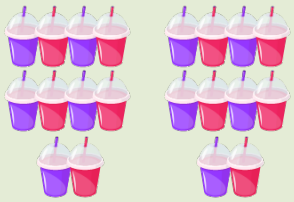

smoothies

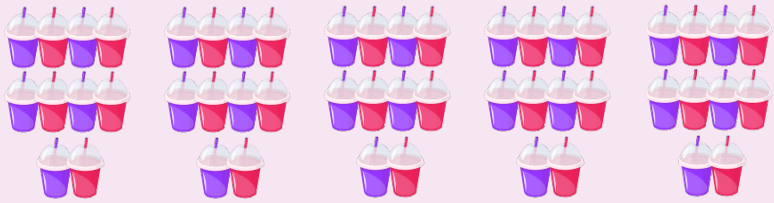

smoothies

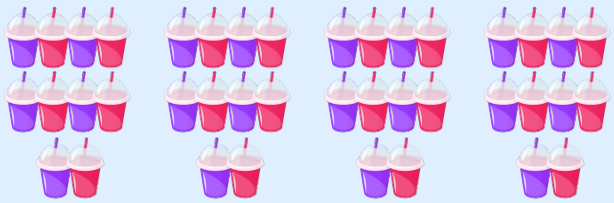

smoothies

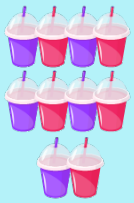

smoothies

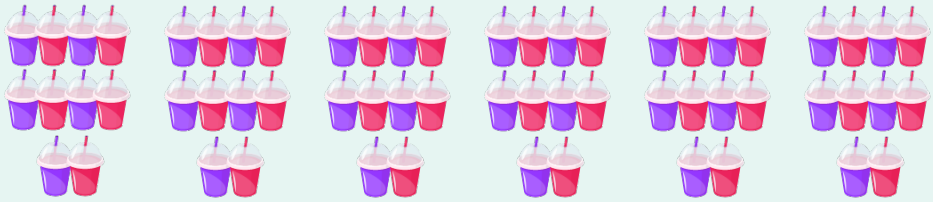

smoothies

Download the Curriculum-based **INFIQ** Digital Workbook from the App Store for **UNLIMITED QUESTIONS**

www.infiq.education
INFINITE QUIZZES

# Counting & Number Patterns - Skip Count By 10s

Name _____ Date _____

## Count by 10s and write how many oranges are there in all?

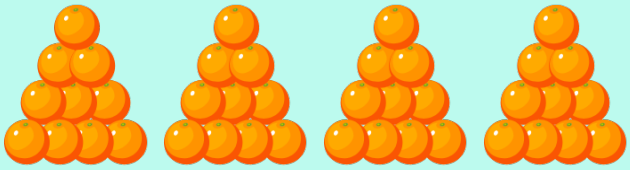

oranges

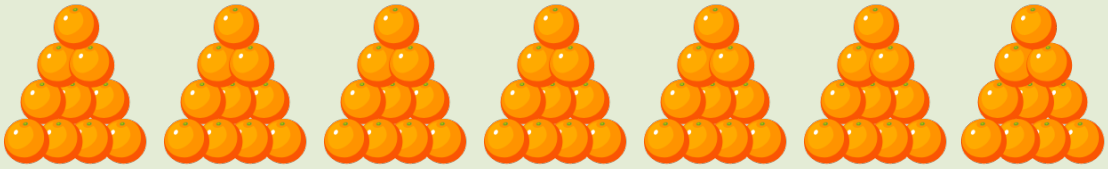

oranges

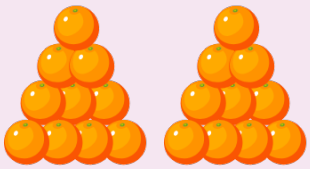

oranges

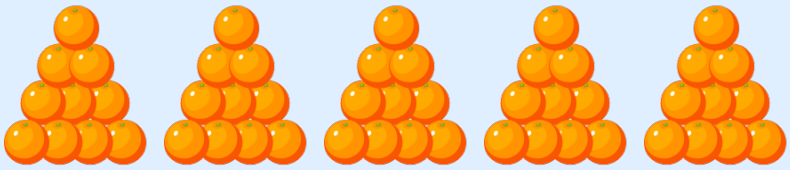

oranges

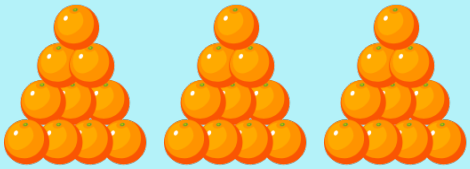

oranges

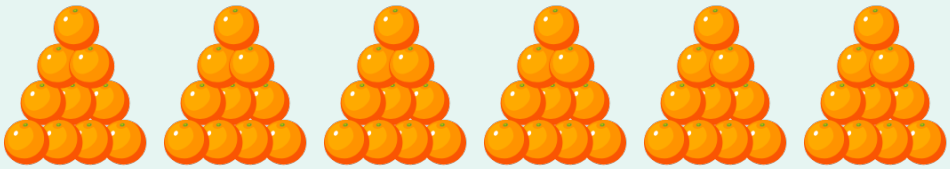

oranges

Download the Curriculum-based **INFIQ** Digital Workbook from the App Store for **UNLIMITED QUESTIONS**

www.infiq.education
INFINITE QUIZZES

# Counting & Number Patterns - Skip Count By 10s

Name _____ Date _____

## Count by 10s and write how many stars are there in all?

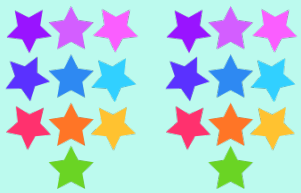

stars

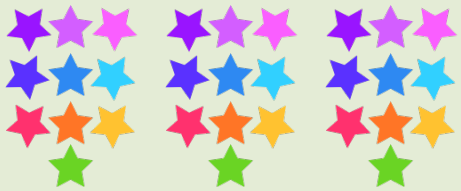

stars

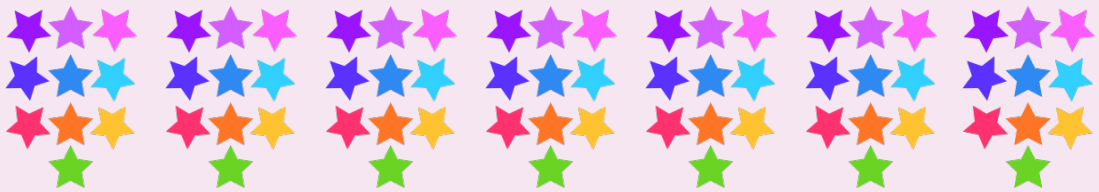

stars

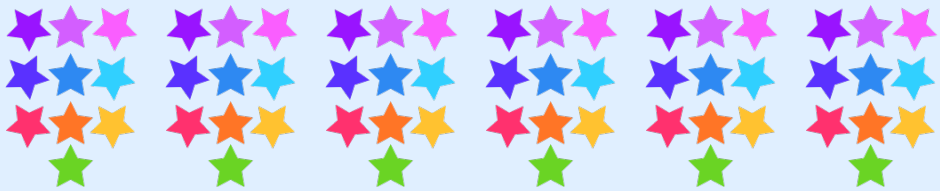

stars

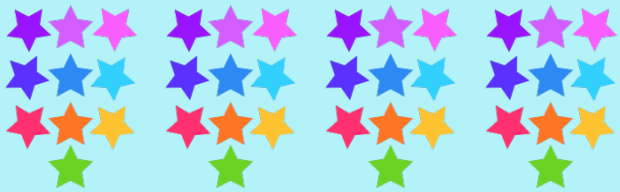

stars

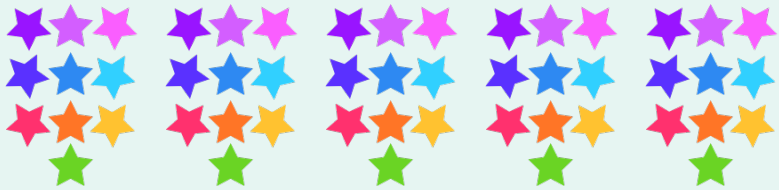

stars

Download the Curriculum-based **INFIQ** Digital Workbook from the App Store for **UNLIMITED QUESTIONS**

www.infiq.education
INFINITE QUIZZES