Counting & Number Patterns - Skip Count By 2s

Name _____ Date _____

Count by 2s and write how many candles are there in all?

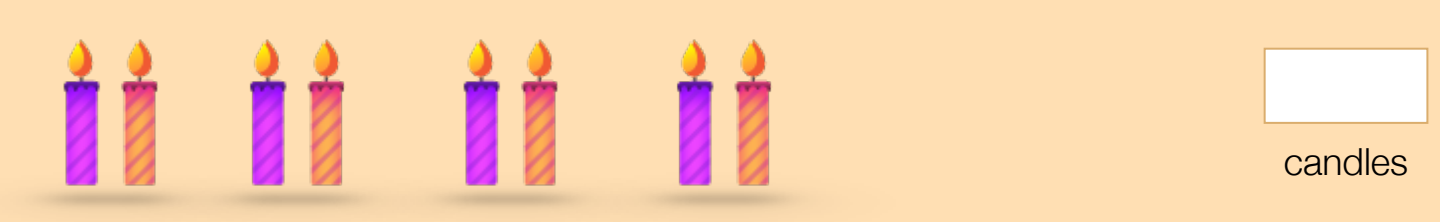

_____ candles

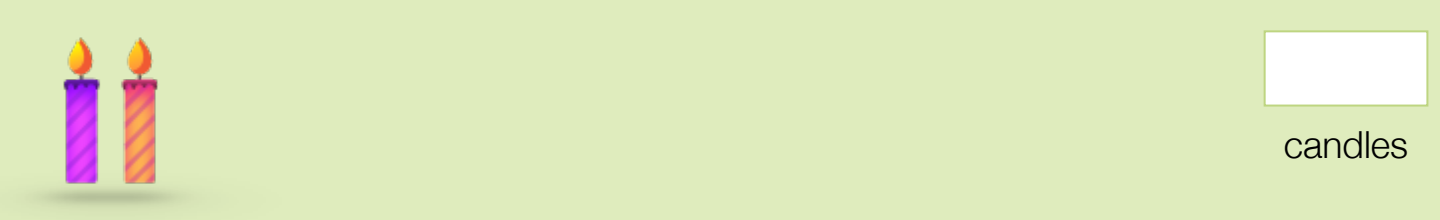

_____ candles

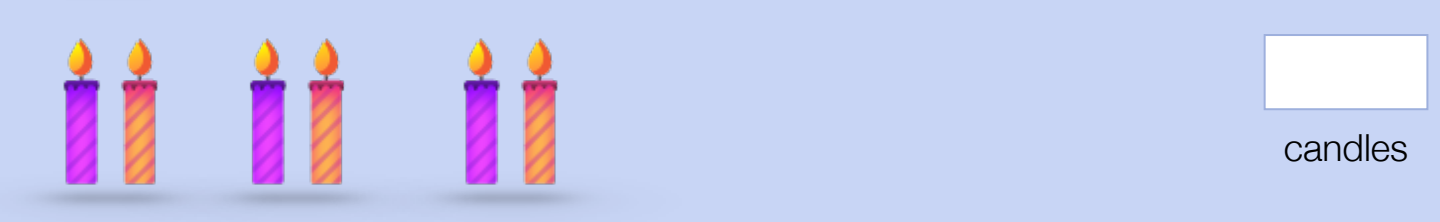

_____ candles

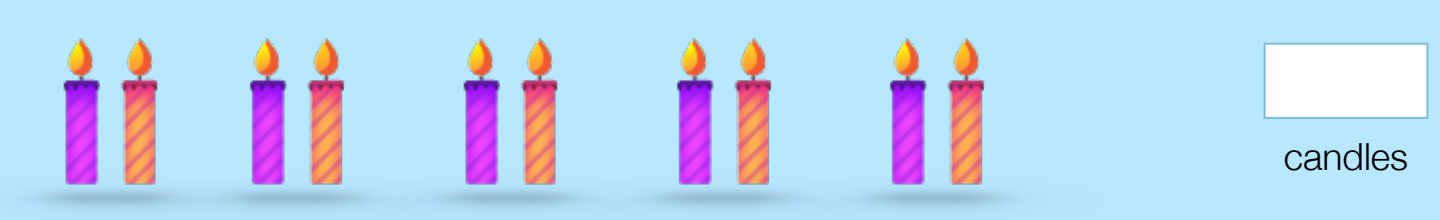

_____ candles

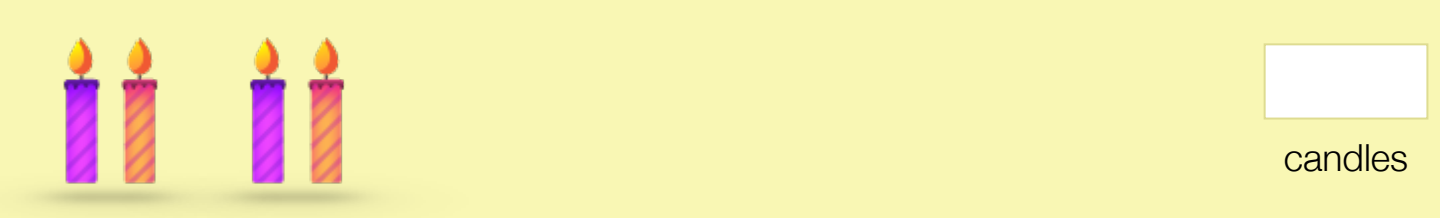

_____ candles

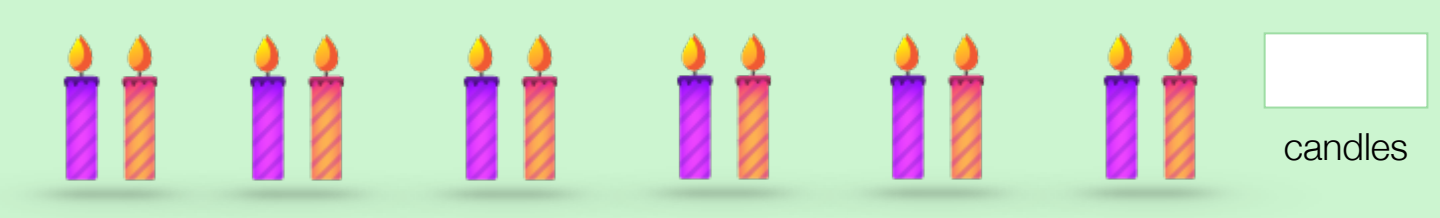

_____ candles

Download the Curriculum-based **INFIQ** Digital Workbook from the App Store for **UNLIMITED QUESTIONS**

www.infiq.education
INFINITE QUIZZES