Counting & Number Patterns - Skip Count By 5s

Name _____ Date _____

Count by 5s and write how many trees are there in all?

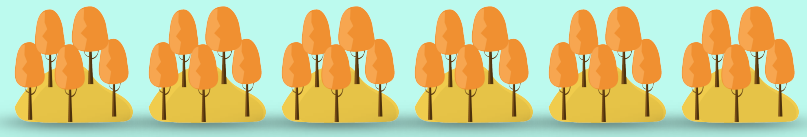

trees

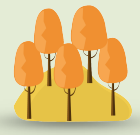

trees

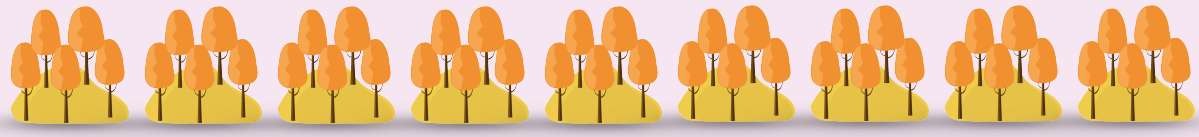

trees

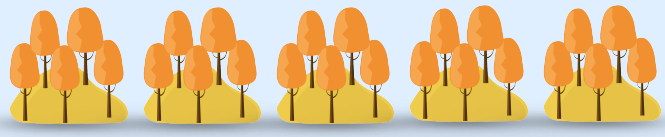

trees

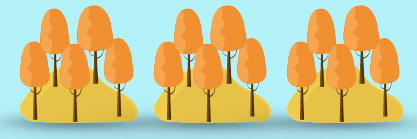

trees

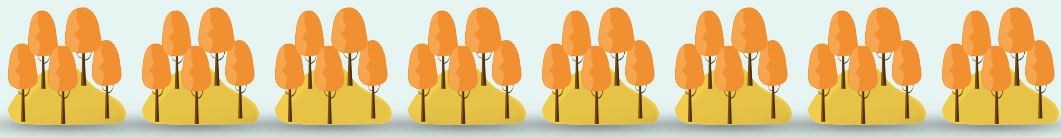

trees

Download the Curriculum-based **INFIQ** Digital Workbook from the App Store for **UNLIMITED QUESTIONS**

www.infiq.education
INFINITE QUIZZES