Subtract Single Digit Numbers - Subtract By Comparison

Name _____ Date _____

How many more burgers are there than the number of donuts?

Compare the number of items in each set and write your answer in the box against the set.

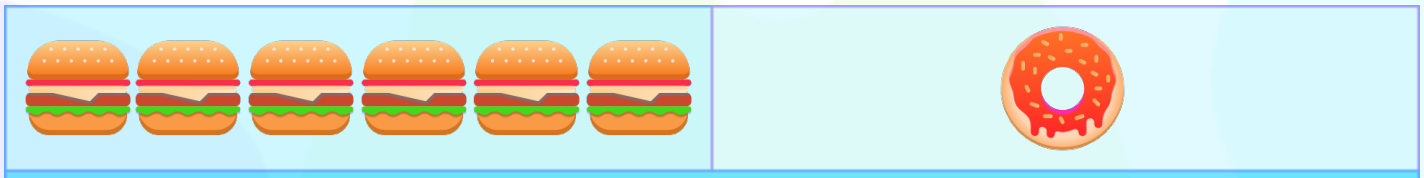

more burgers

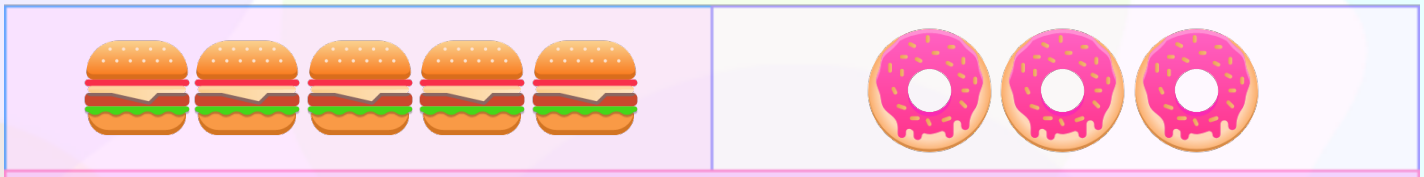

more burgers

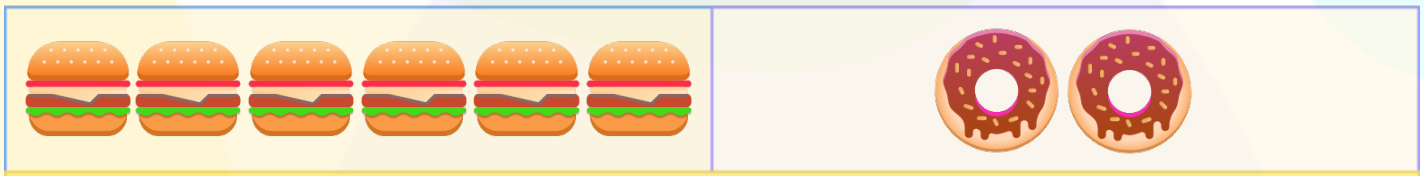

more burgers

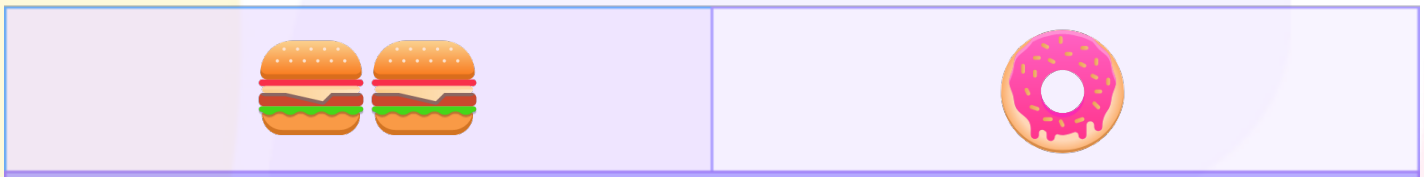

more burgers

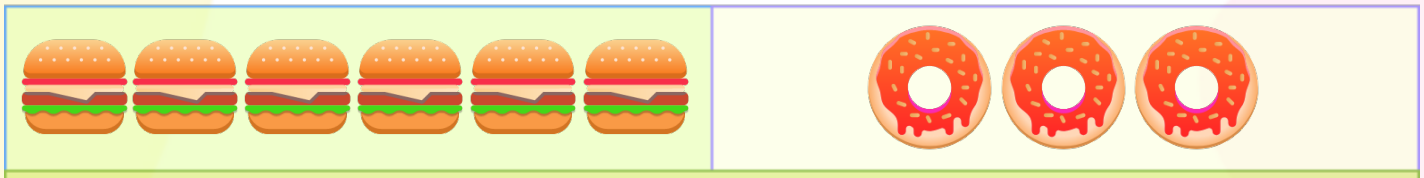

more burgers

Download the Curriculum-based **INFIQ** Digital Workbook from the App Store for **UNLIMITED QUESTIONS**

www.infiq.education
INFINITE QUIZZES