Subtract Single Digit Numbers - Subtraction Sentences Up To 10

Name _____ Date _____

Complete the subtraction sentence

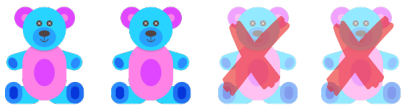

Count the number of teddy bears that have not been struck.

4 - ____ = ____

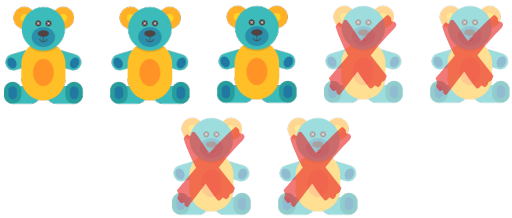

____ - ____ = ____

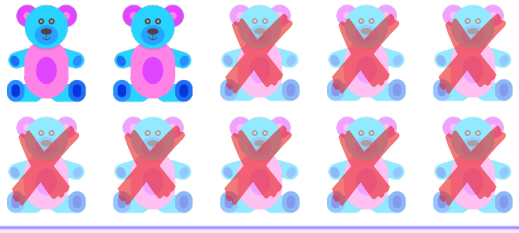

____ - ____ = ____

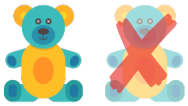

2 - ____ = ____

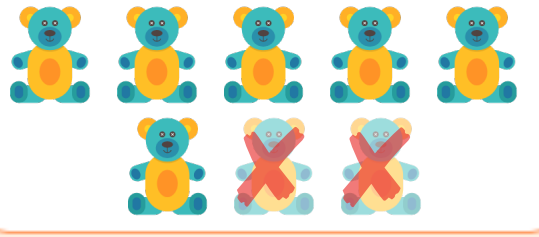

8 - ____ = ____

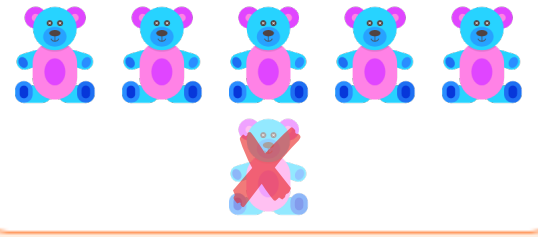

____ - 1 = ____

Download the Curriculum-based **INFIQ** Digital Workbook from the App Store for **UNLIMITED QUESTIONS**