Subtract Single Digit Numbers - Subtraction Sentences Up To 10

Name _____ Date _____

Complete the subtraction sentence.

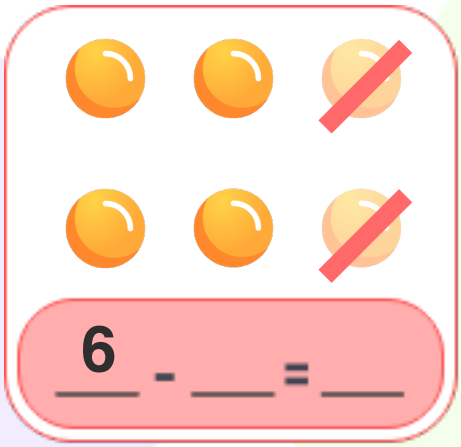

6 - ___ = ___

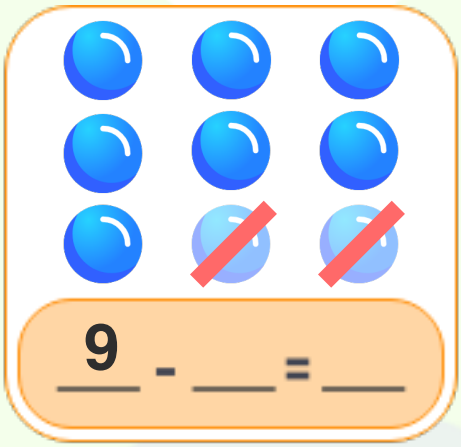

9 - ___ = ___

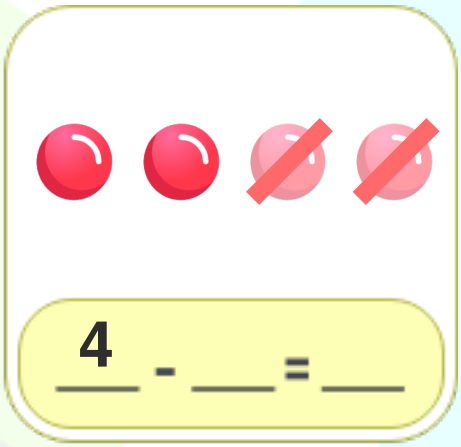

4 - ___ = ___

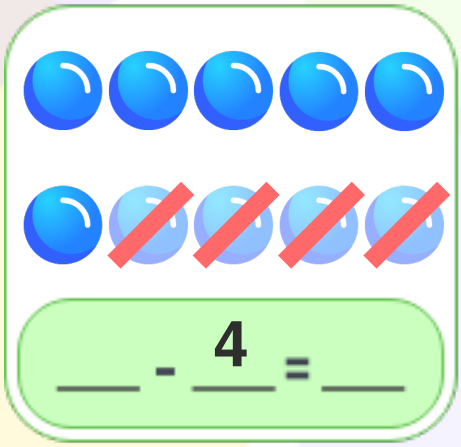

___ - 4 = ___

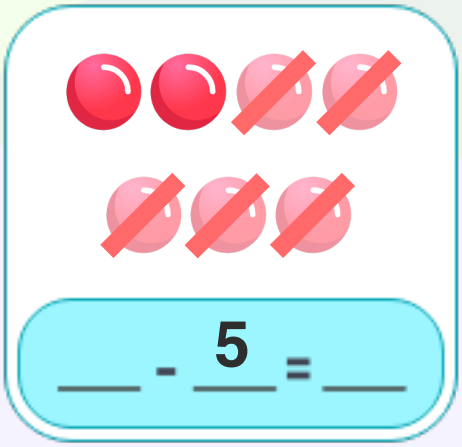

___ - 5 = ___

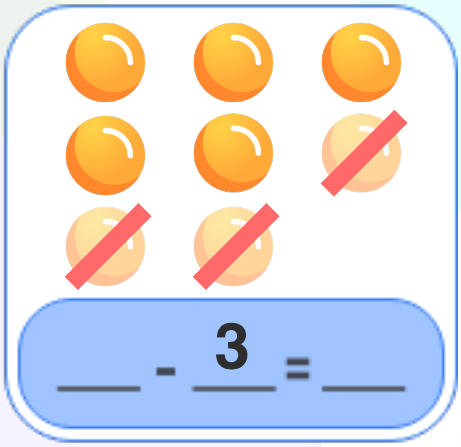

___ - 3 = ___

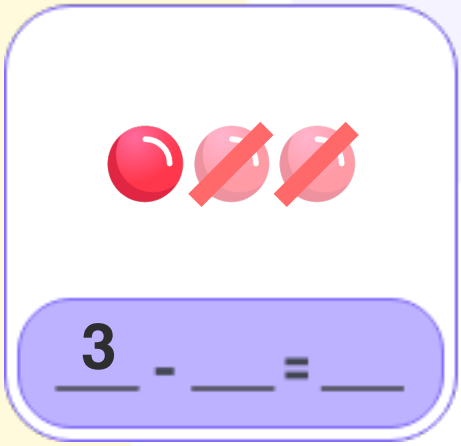

3 - ___ = ___

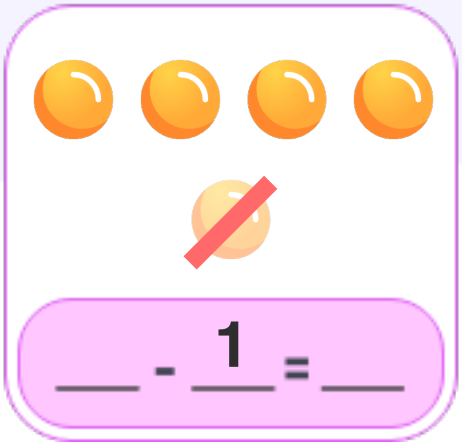

___ - 1 = ___

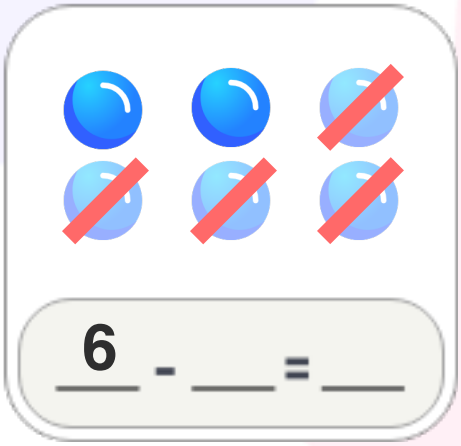

6 - ___ = ___

Download the Curriculum-based **INFIQ** Digital Workbook from the App Store for **UNLIMITED QUESTIONS**