Subtract Up To 20 - 2 Digit - 1 Digit With Models - Up To 20

Name _____ Date _____

Subtract (Count The Pictures That Are Not Struck Out To Subtract)

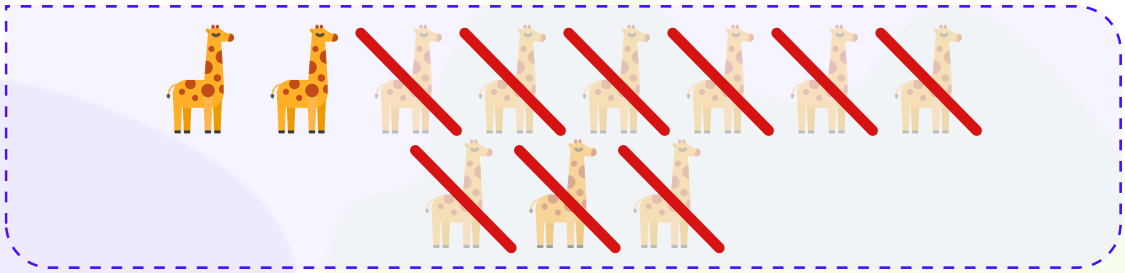

11 - 9 = ____

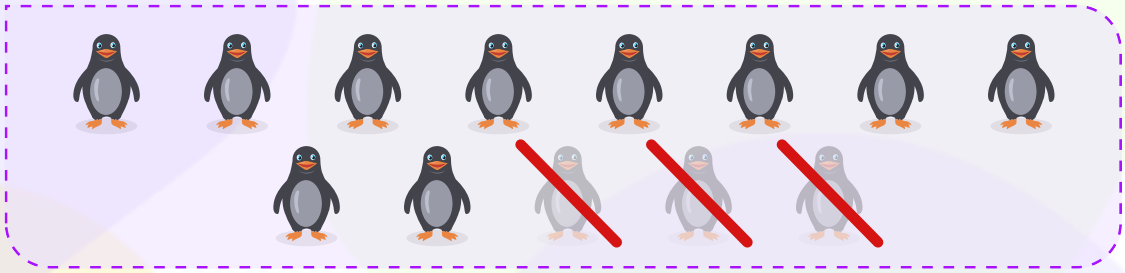

13 - 3 = ____

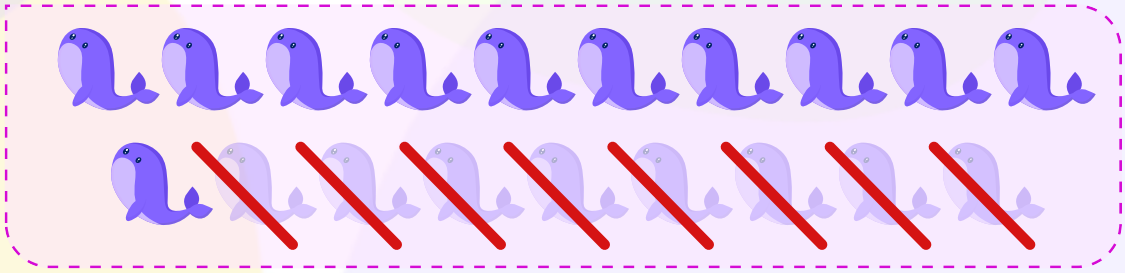

19 - 8 = ____

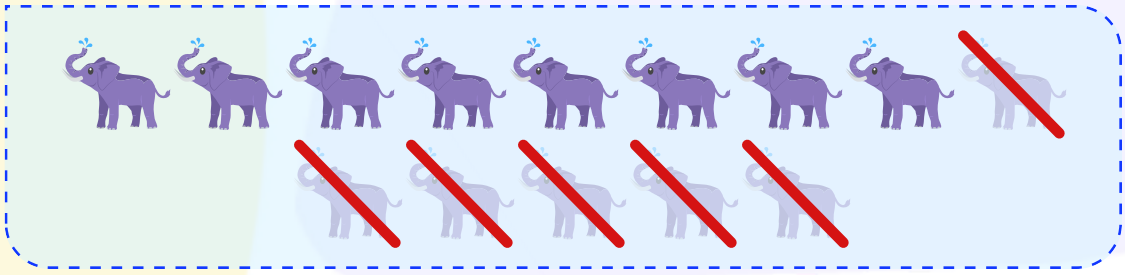

14 - 6 = ____

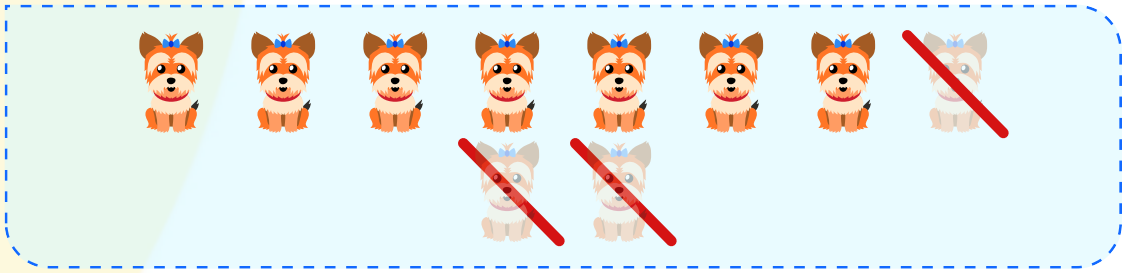

10 - 3 = ____

Download the Curriculum-based **INFIQ** Digital Workbook from the App Store for **UNLIMITED QUESTIONS**

www.infiq.education
INFINITE QUIZZES