Subtract Up To 20 - 2 Digit - 1 Digit With Models - Up To 20

Name _____ Date _____

Subtract (Count The Pictures That Are Not Struck Out To Subtract)

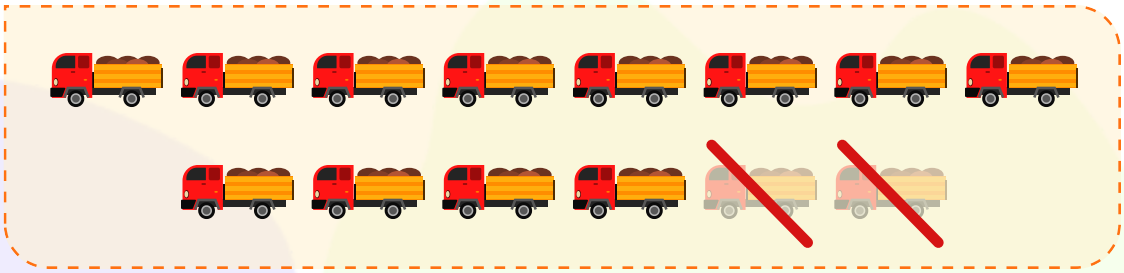

14 - 2 = ____

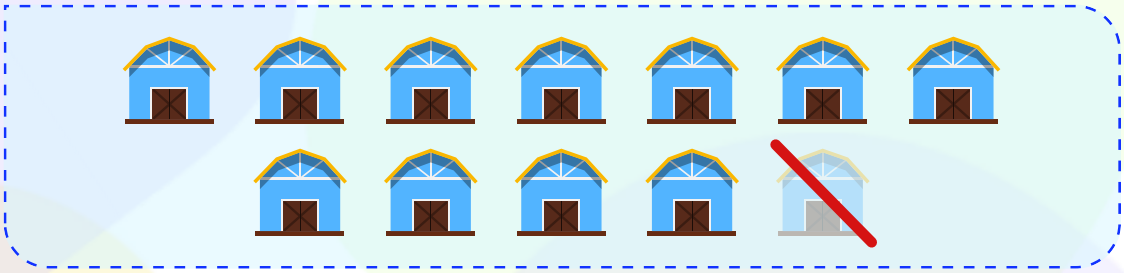

12 - 1 = ____

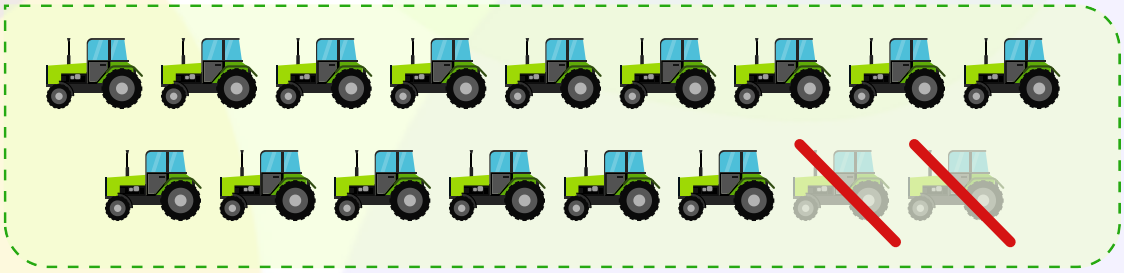

17 - 2 = ____

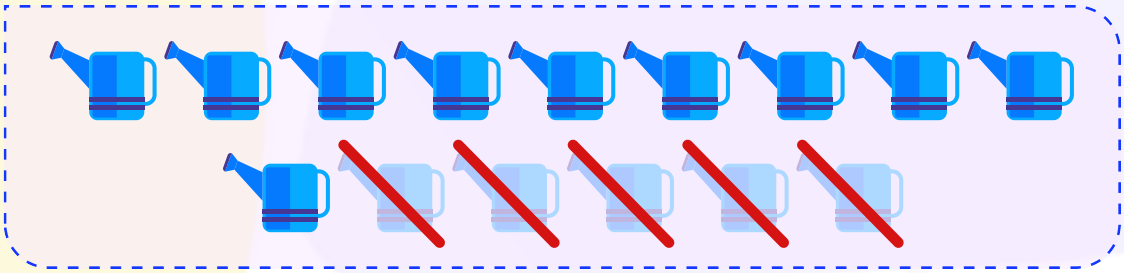

15 - 5 = ____

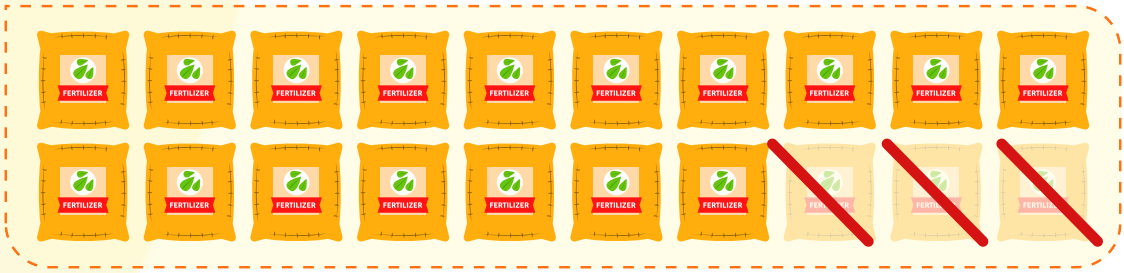

20 - 3 = ____

Download the Curriculum-based **INFIQ** Digital Workbook from the App Store for **UNLIMITED QUESTIONS**