Subtract Up To 20 - 2 Digit - 1 Digit With Models - Up To 20

Name _____ Date _____

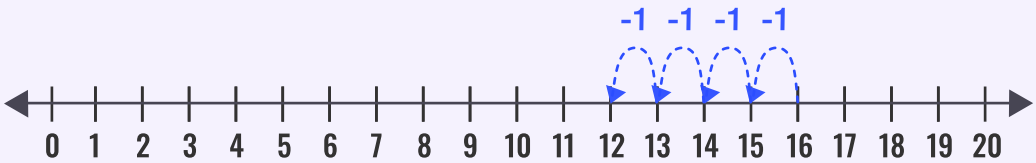

Complete the subtraction sentences using the number line

16 - 4 = ____

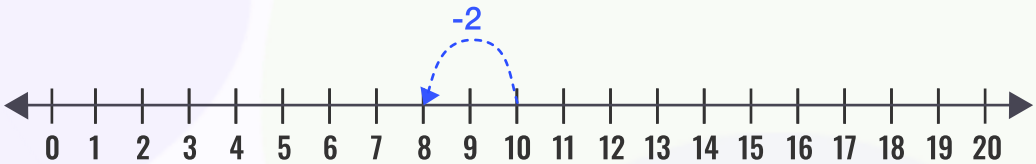

10 - 2 = ____

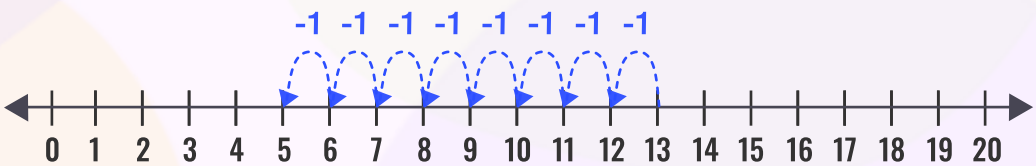

13 - 8 = ____

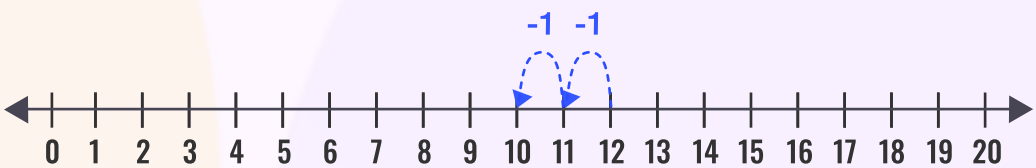

12 - 2 = ____

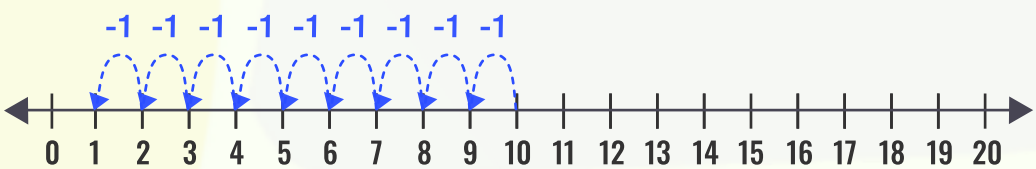

10 - 9 = ____

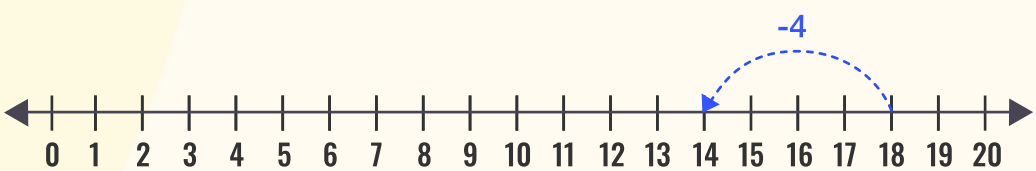

18 - 4 = ____

Download the Curriculum-based **INFIQ** Digital Workbook from the App Store for **UNLIMITED QUESTIONS**

www.infiq.education
INFINITE QUIZZES