Subtract Up To 20 - Subtract 6

Name _____ Date _____

Complete the subtraction sentences using the pictures

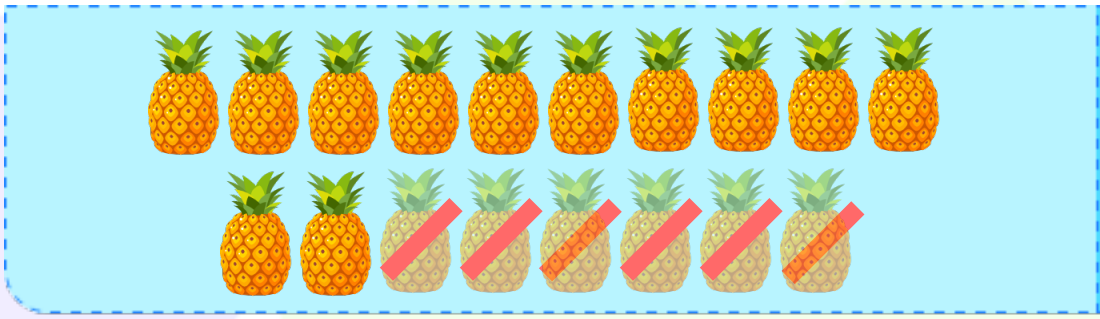

18 - ___ = ___

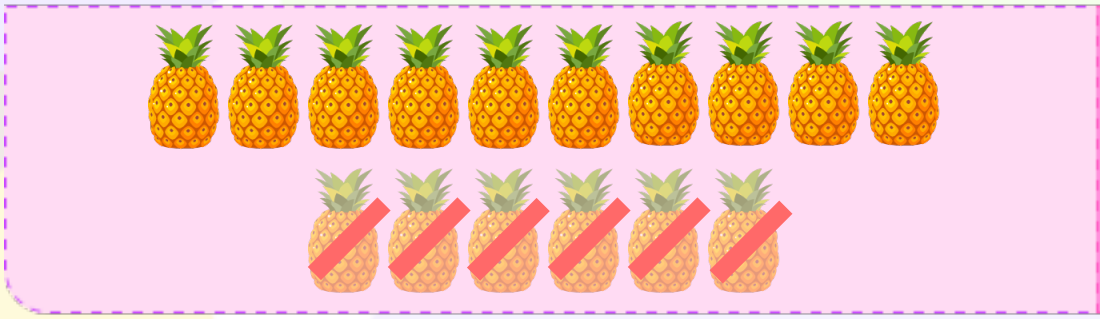

___ - 6 = ___

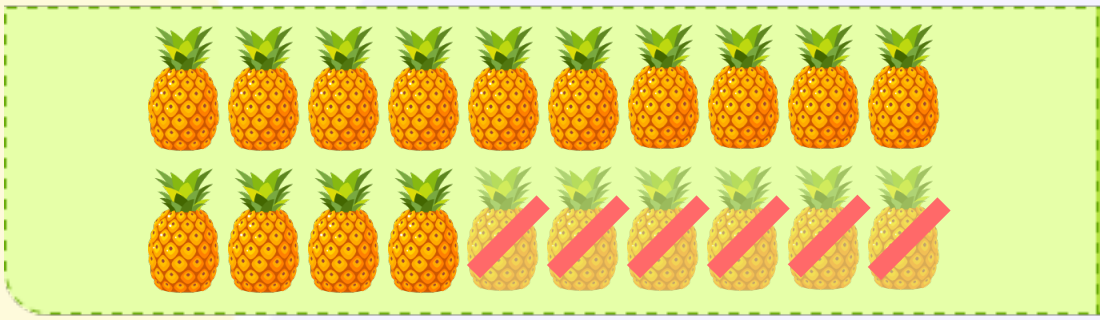

20 - ___ = ___

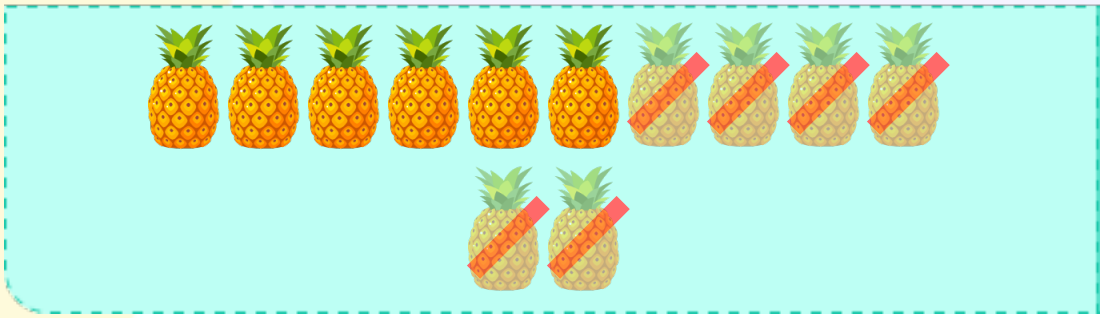

___ - 6 = ___

Download the Curriculum-based **INFIQ** Digital Workbook from the App Store for **UNLIMITED QUESTIONS**

www.infiq.education
INFINITE QUIZZES