Subtract Up To 20 - Subtract 7

Name _____ Date _____

Subtract 7.

10 - 7	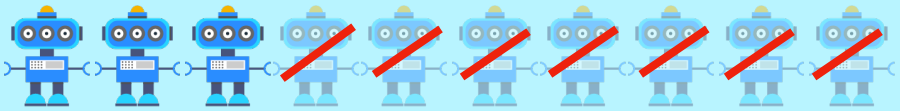	=	3
20 - 7	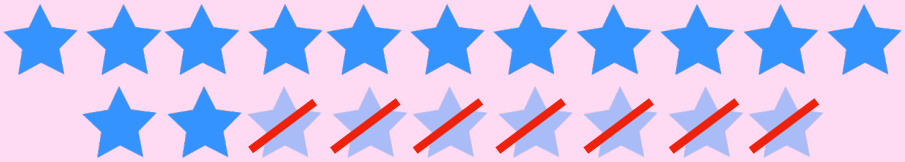	=	
14 - 7	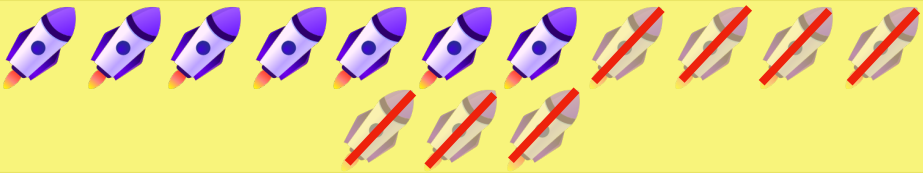	=	
8 - 7	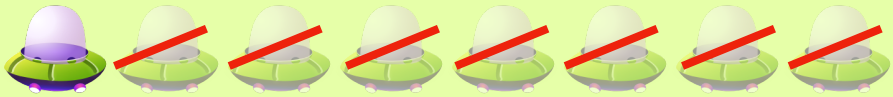	=	
12 - 7	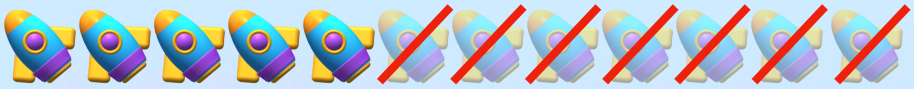	=	
9 - 7	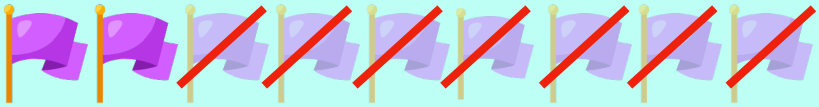	=	
11 - 7	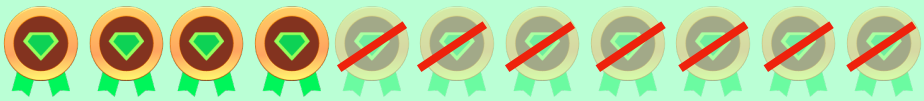	=	

Download the Curriculum-based **INFIQ** Digital Workbook from the App Store for **UNLIMITED QUESTIONS**

www.infiq.education
INFINITE QUIZZES