# Subtract Up To 20 - Subtract 9

Name _____ Date _____

## Subtract 9.

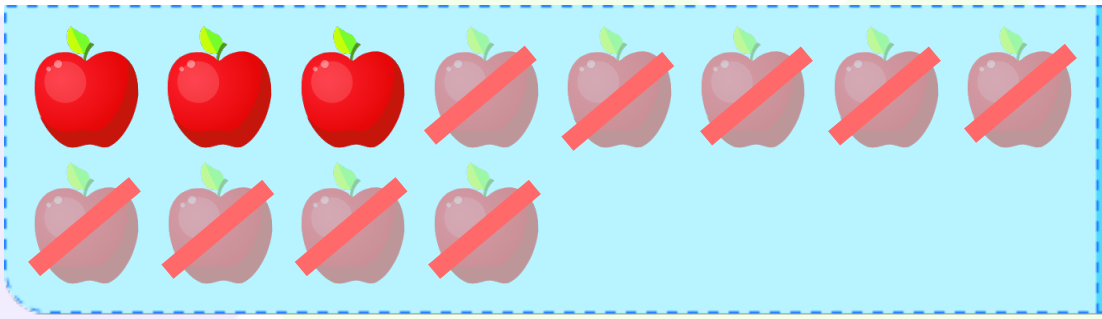

12 - 9 = ___

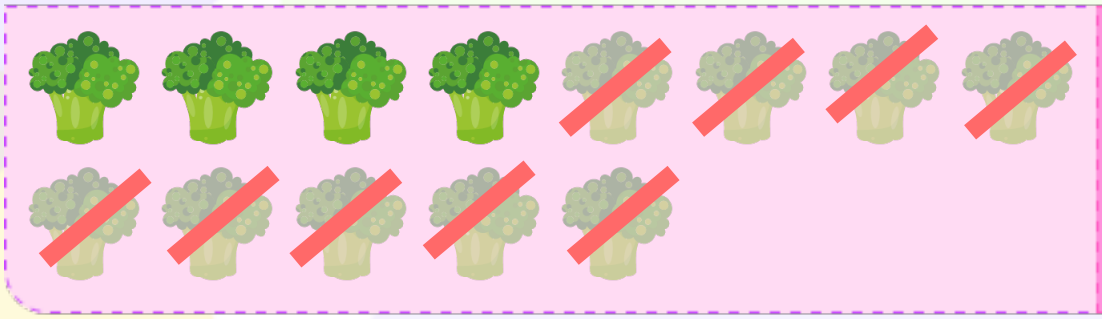

13 - 9 = ___

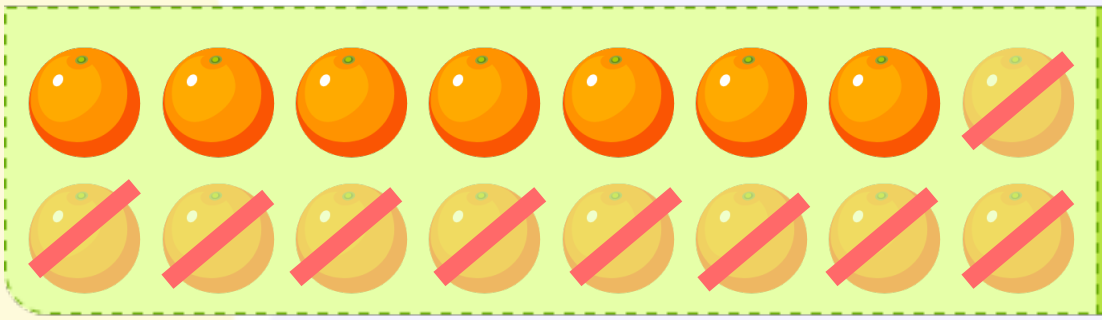

16 - 9 = ___

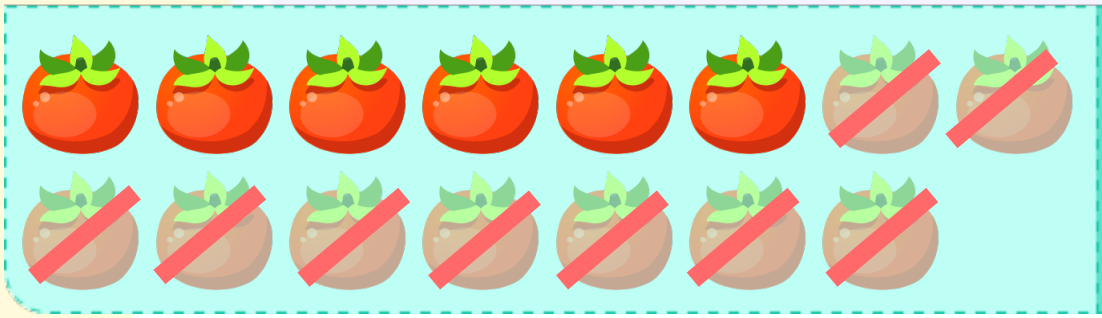

15 - 9 = ___

Download the Curriculum-based **INFIQ** Digital Workbook from the App Store for **UNLIMITED QUESTIONS**

www.infiq.education
INFINITE QUIZZES