Add Single Digit Numbers - Add 3

Name _____ Date _____

Find the total number of alarm clocks for each group

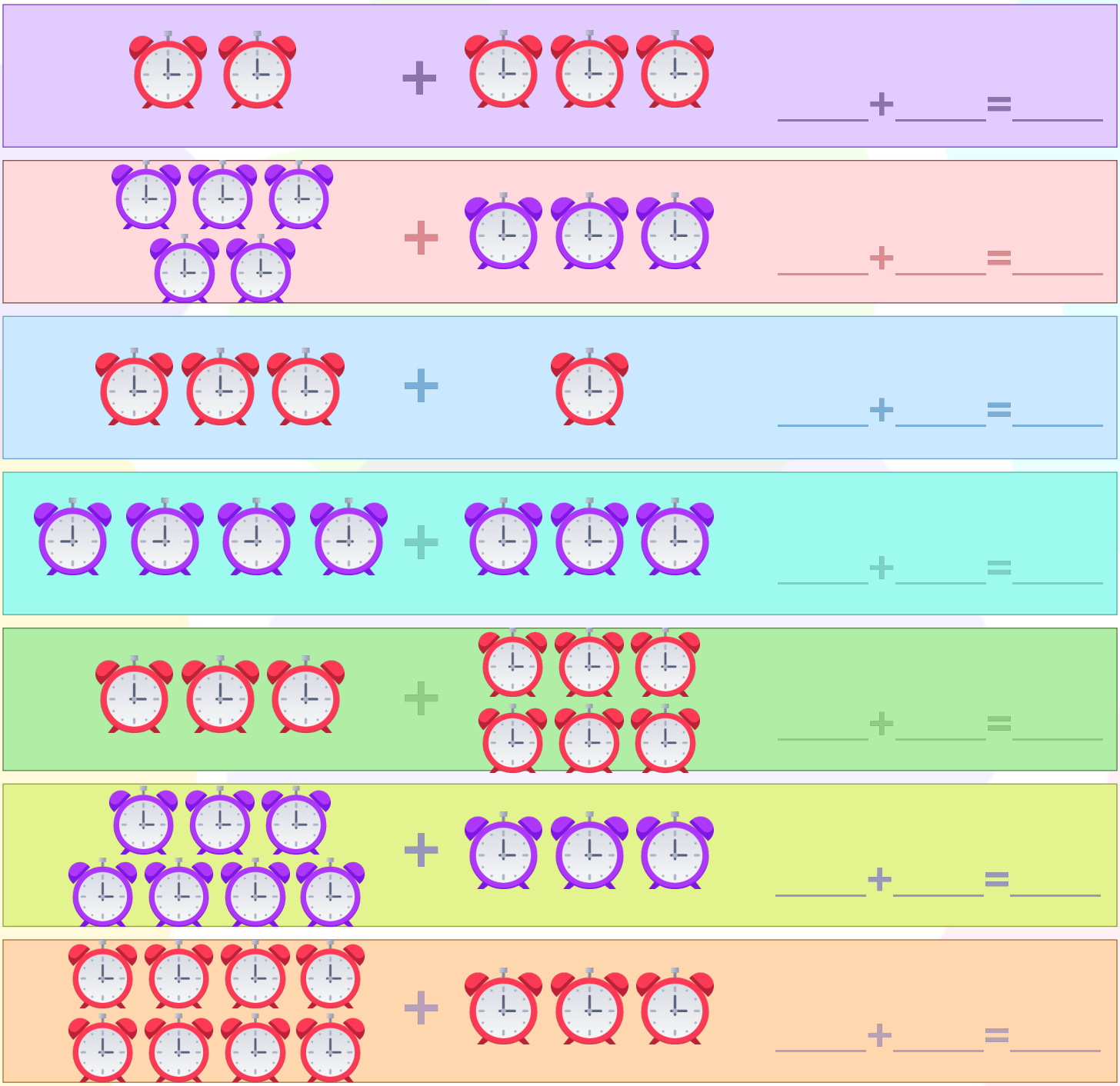

(Count the number of alarm clocks in each group and complete the addition sentence)

Download the Curriculum-based **INFIQ** Digital Workbook from the App Store for **UNLIMITED QUESTIONS**

www.infiq.education

INFINITE QUIZZES