Add Single Digit Numbers - Add 7

Name _____ Date _____

Find the total number of gems (Count the number of gems for each group and write the sum)

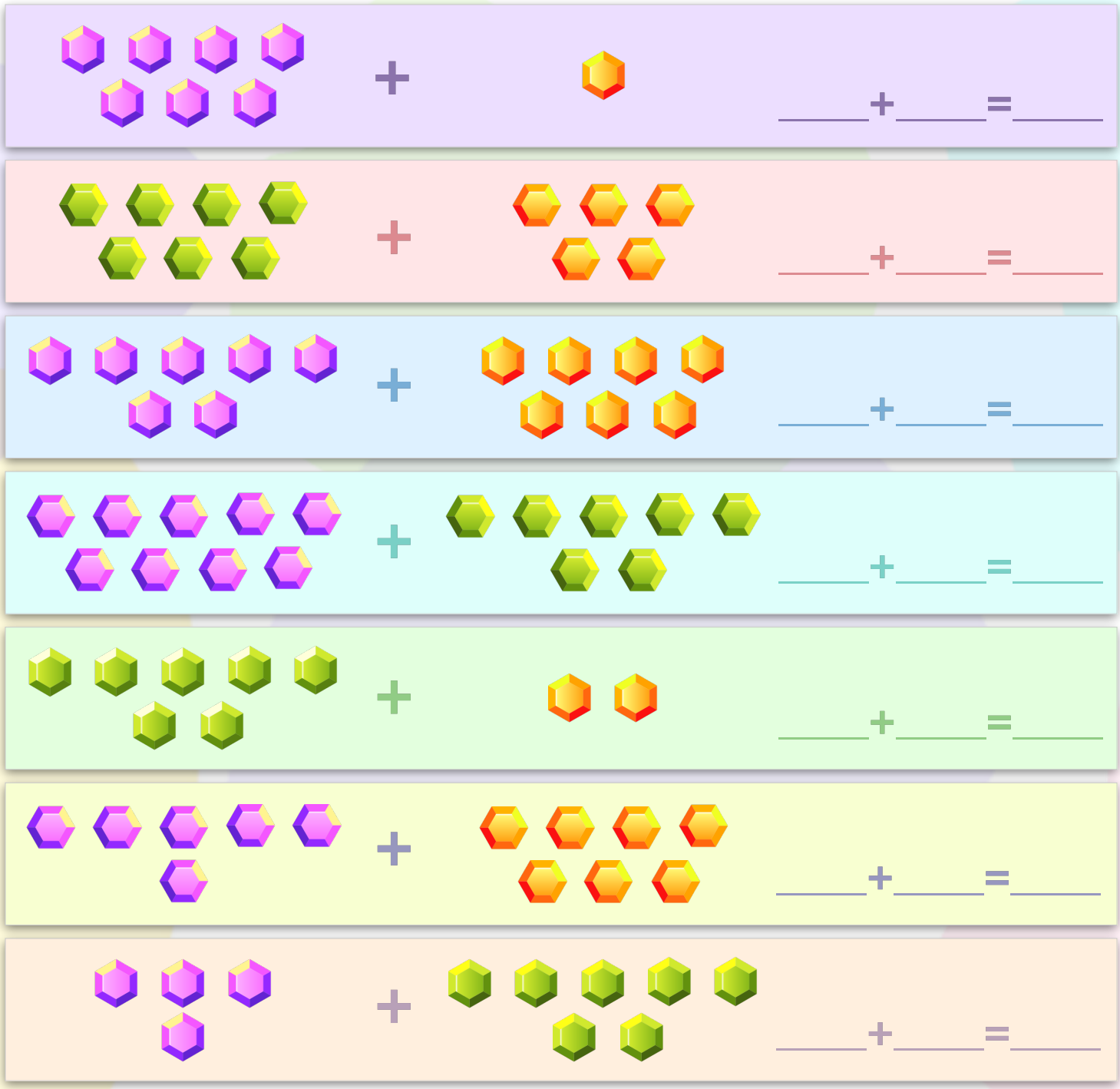

Download the Curriculum-based **INFIQ** Digital Workbook from the App Store for **UNLIMITED QUESTIONS**

www.infiq.education
INFINITE QUIZZES