Add Single Digit Numbers - Adding with Pictures - Up To 10

Name _____ Date _____

How many snails? (Count the number of snails for each group and write the sum.)

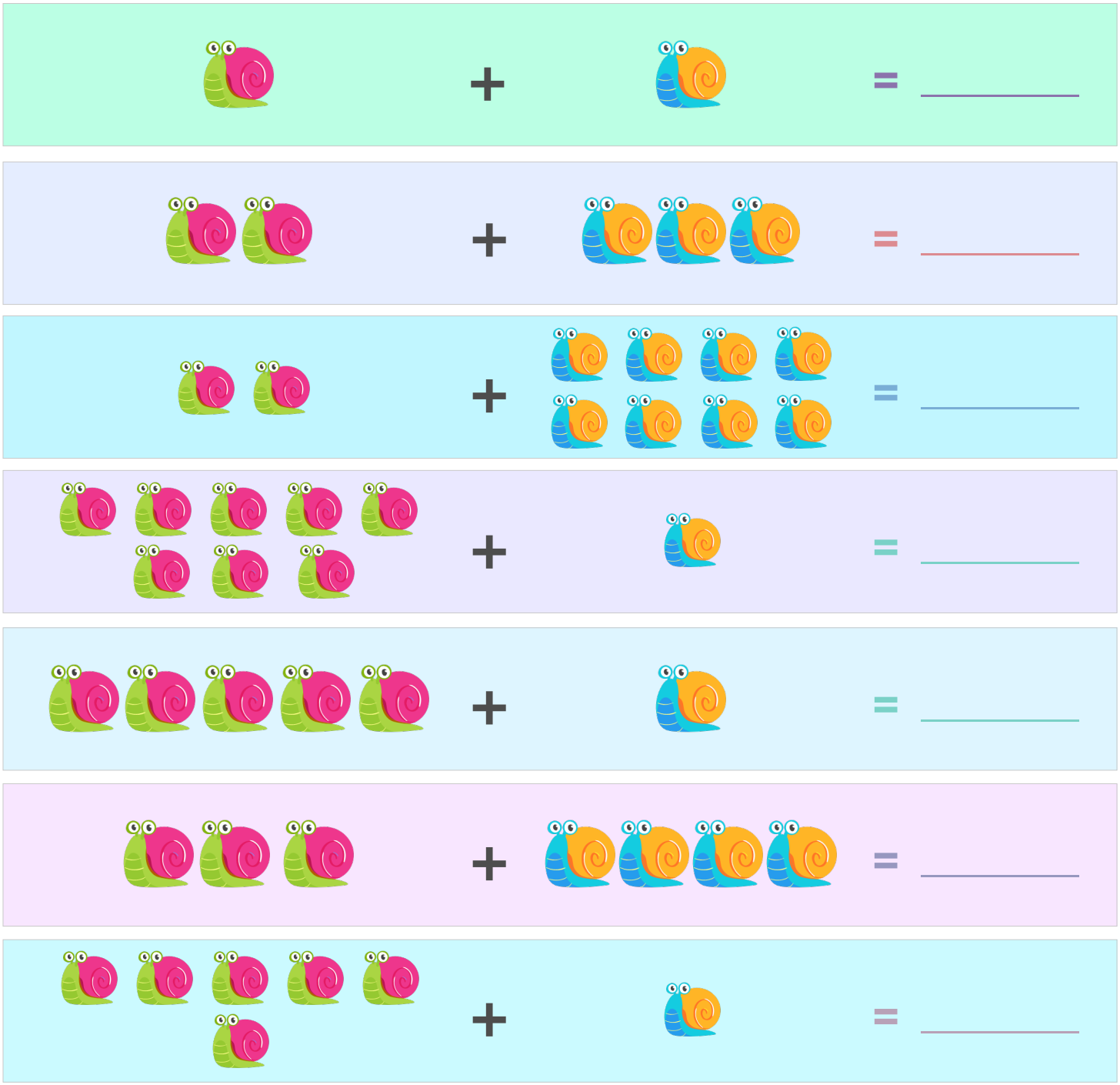

Download the Curriculum-based **INFIQ** Digital Workbook from the App Store for **UNLIMITED QUESTIONS**

www.infiq.education
INFINITE QUIZZES