Add Single Digit Numbers - Adding with Pictures

Name _____ Date _____

How many vegetables? (Count the number of vegetables for each group and write the sum.)

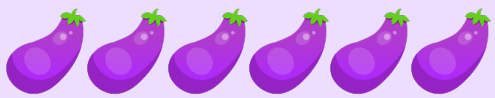
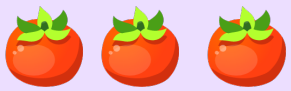

+ + = _____

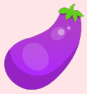
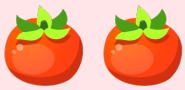

+ + = _____

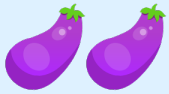
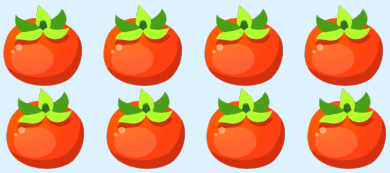

+ + = _____

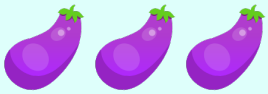
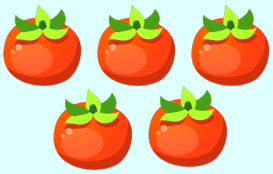

+ + = _____

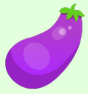
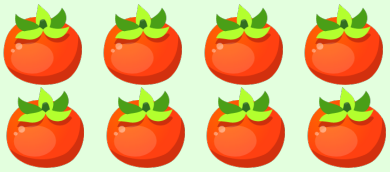

+ + = _____

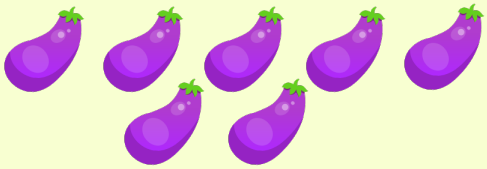
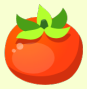

+ + = _____

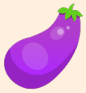
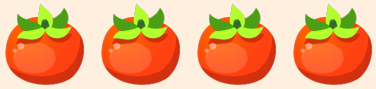

+ + = _____

Download the Curriculum-based **INFIQ** Digital Workbook from the App Store for **UNLIMITED QUESTIONS**

www.infiq.education
INFINITE QUIZZES