Add Single Digit Numbers - Addition Sentences Up To 10

Name _____ Date _____

How many trees?

Count the number of trees in each group and complete the addition sentence.

1

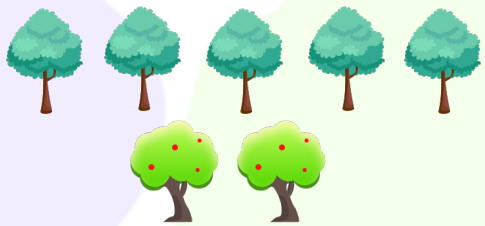

_____ + _____ = ☐

2

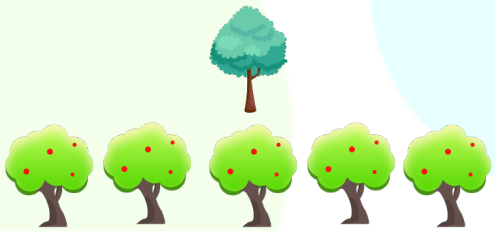

_____ + _____ = ☐

3

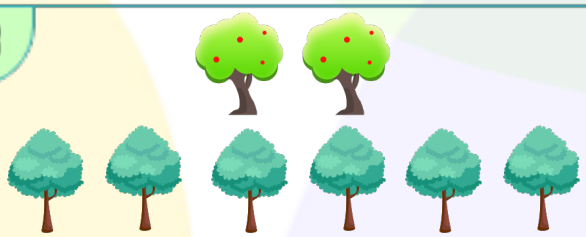

_____ + _____ = ☐

4

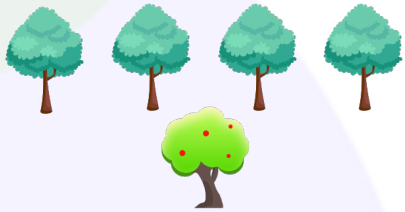

_____ + _____ = ☐

5

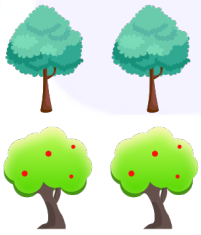

_____ + _____ = ☐

6

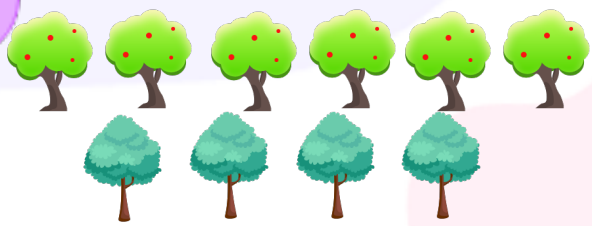

_____ + _____ = ☐

Download the Curriculum-based **INFIQ** Digital Workbook from the App Store for **UNLIMITED QUESTIONS**

www.infiq.education

INFINITE QUIZZES