MATH WORKBOOK

INFIQ
Infinite Quizzes

Because Math Needs Practice

Also available, Comprehensive Digital Math Workbook For Grades 1-5

A lot more curriculum-based worksheets at www.infiq.education

Grade 01

Add Single Digit Numbers

Addition Sentences (up to 10)

Add Single Digit Numbers - Addition Sentences Up To 10

Name _____ Date _____

How many table lamps?

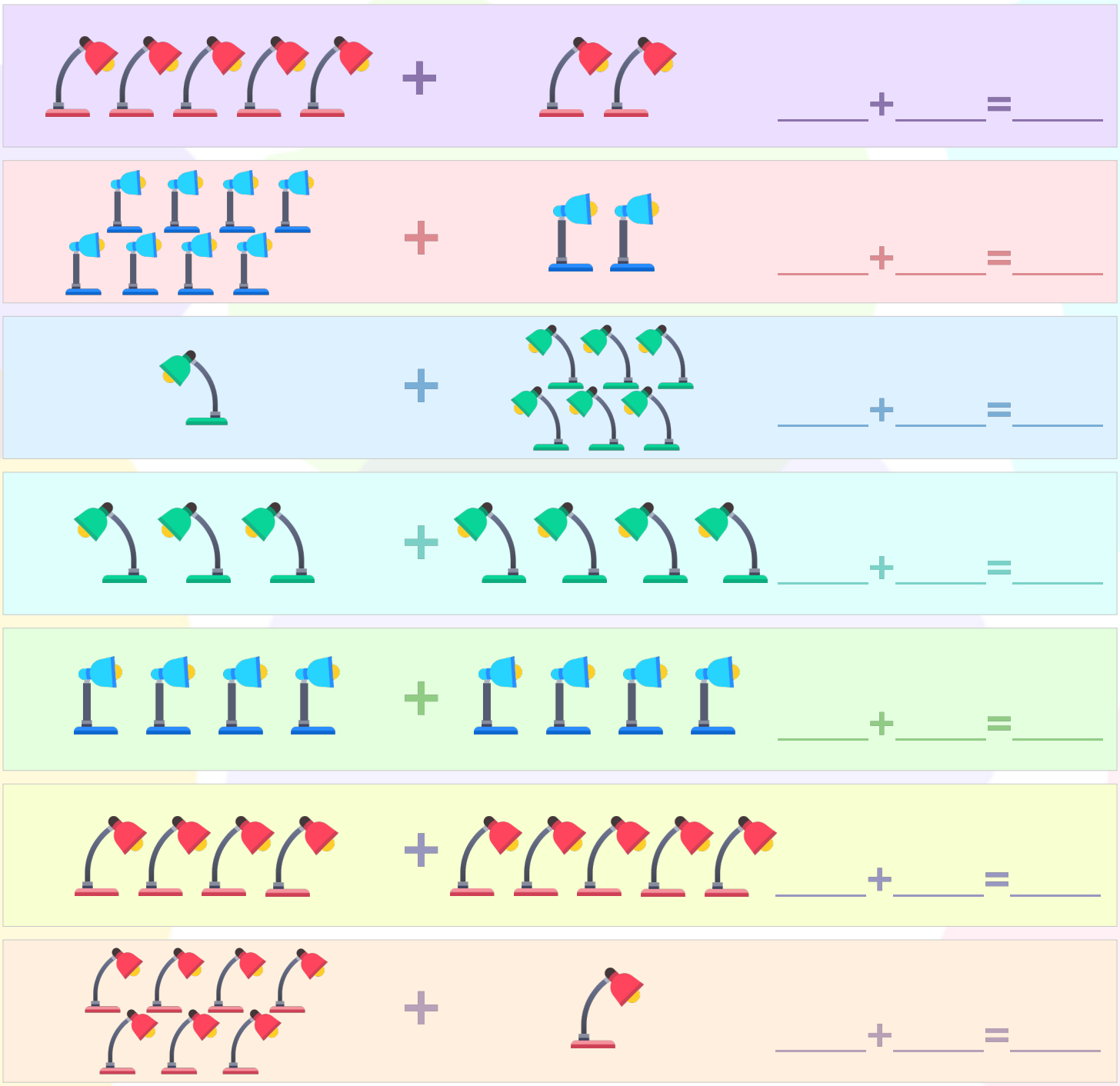

(Count the number of table lamps in each group and complete the addition sentence)

Download the Curriculum-based **INFIQ** Digital Workbook from the App Store for **UNLIMITED QUESTIONS**

Add Single Digit Numbers - Addition Sentences Up To 10

Name _____ Date _____

Complete the addition sentence

Count the number of badges in each group and complete the addition sentence.

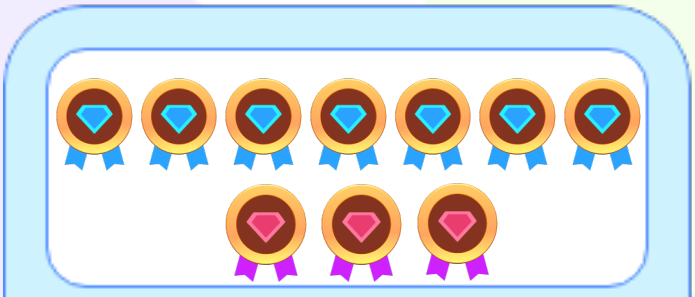

_____ + _____ = _____

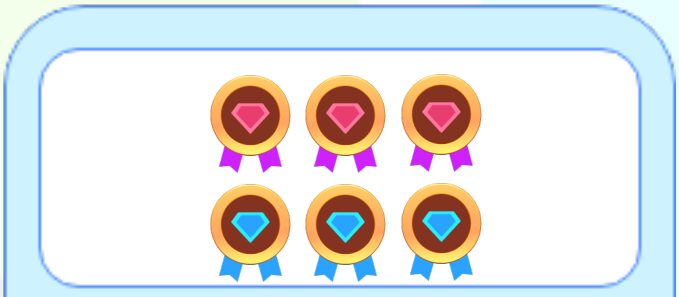

_____ + _____ = _____

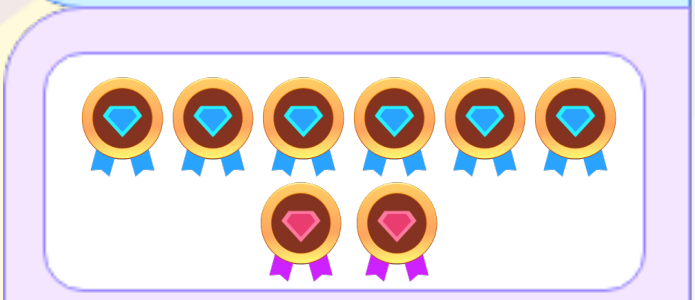

_____ + _____ = _____

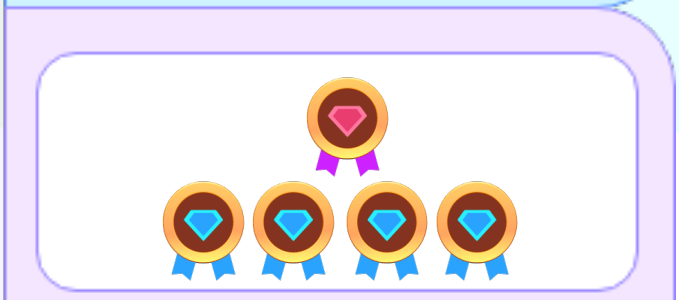

_____ + _____ = _____

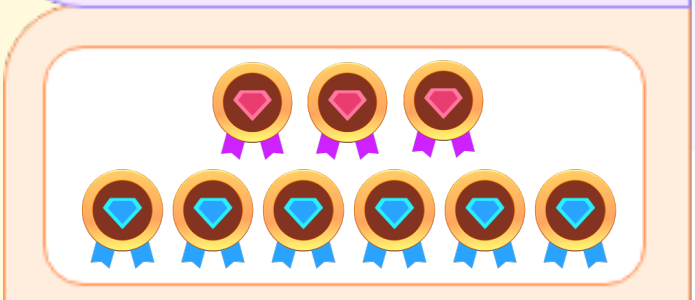

_____ + _____ = _____

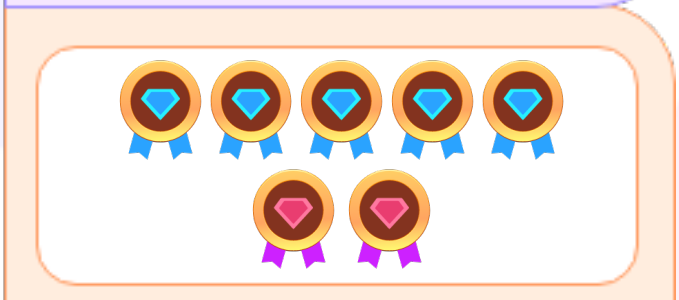

_____ + _____ = _____

Download the Curriculum-based **INFIQ** Digital Workbook from the App Store for **UNLIMITED QUESTIONS**

Add Single Digit Numbers - Addition Sentences Up To 10

Name _____ Date _____

How many T-shirts?

(Count the number of T-shirts in each group and complete the addition sentence)

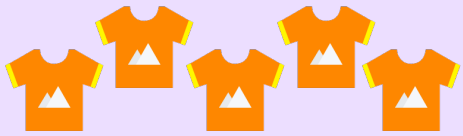

+

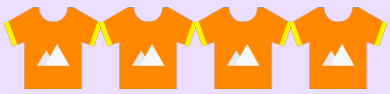

____+____=____

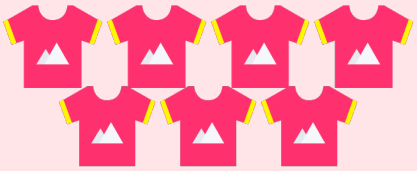

+

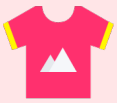

____+____=____

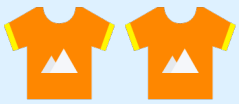

+

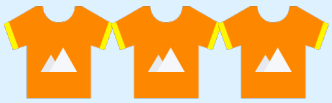

____+____=____

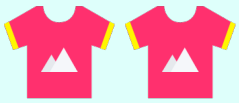

+

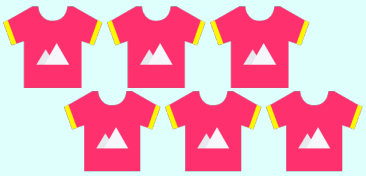

____+____=____

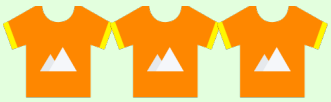

+

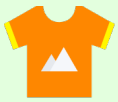

____+____=____

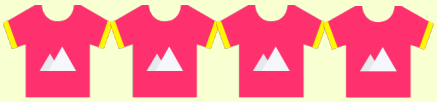

+

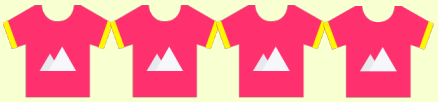

____+____=____

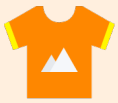

+

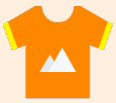

____+____=____

Download the Curriculum-based **INFIQ** Digital Workbook from the App Store for **UNLIMITED QUESTIONS**

www.infiq.education

INFINITE QUIZZES

Add Single Digit Numbers - Addition Sentences Up To 10

Name _____ Date _____

How many presents?

Count the number of presents in each group and complete the addition sentence.

1

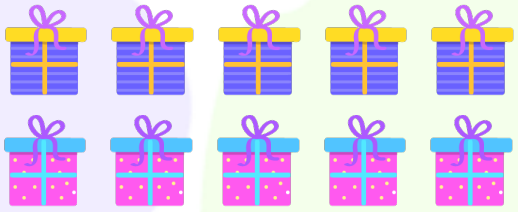

_____ + _____ = ☐

2

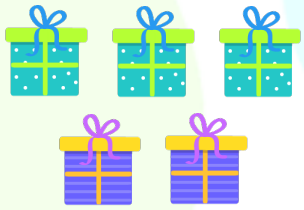

_____ + _____ = ☐

3

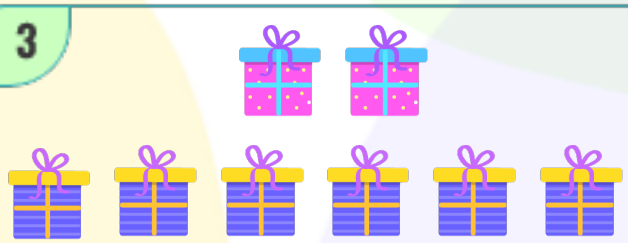

_____ + _____ = ☐

4

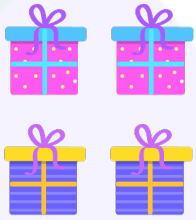

_____ + _____ = ☐

5

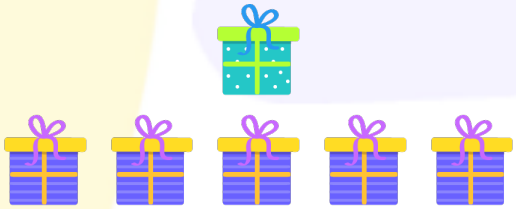

_____ + _____ = ☐

6

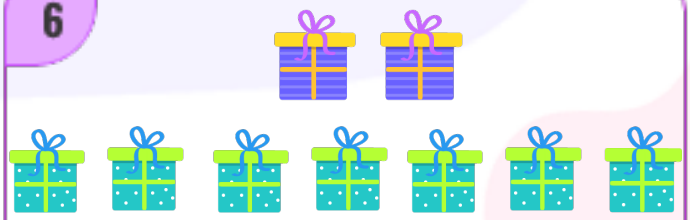

_____ + _____ = ☐

Download the Curriculum-based **INFIQ** Digital Workbook from the App Store for **UNLIMITED QUESTIONS**

Add Single Digit Numbers - Addition Sentences Up To 10

Name _____ Date _____

Complete the addition sentence

Count the number of flowers in each group and complete the addition sentence.

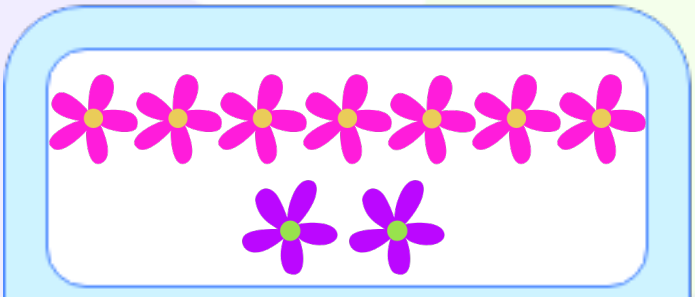

_____ + _____ = _____

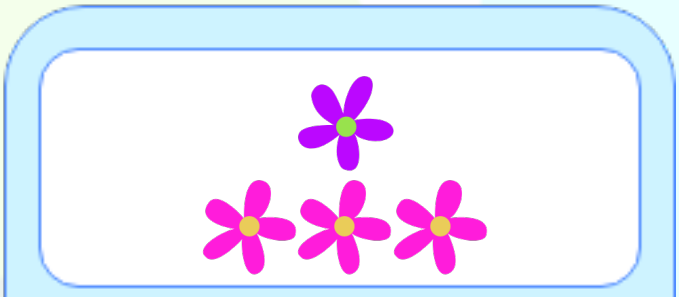

_____ + _____ = _____

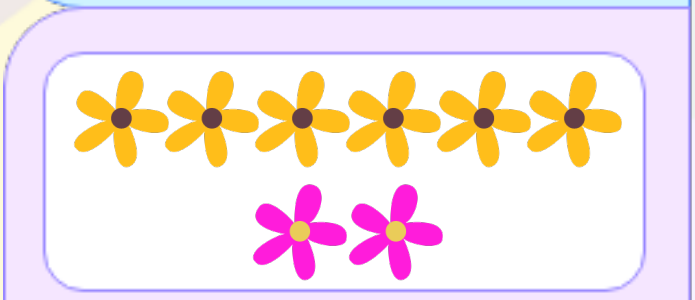

_____ + _____ = _____

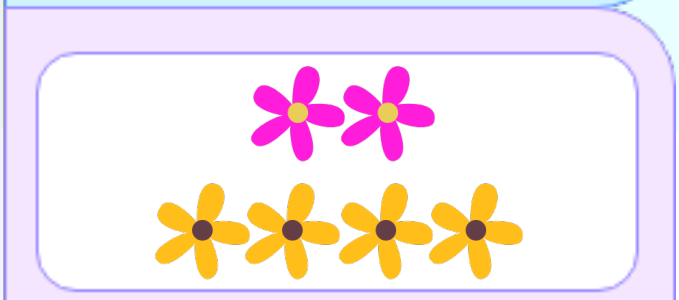

_____ + _____ = _____

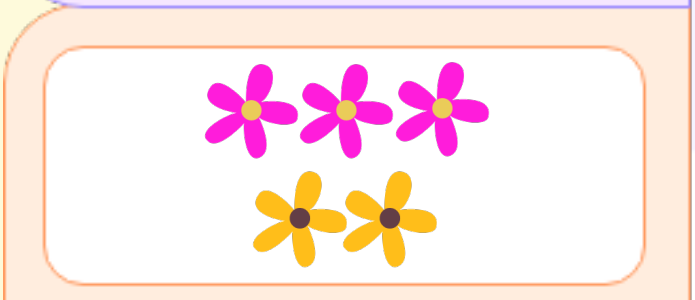

_____ + _____ = _____

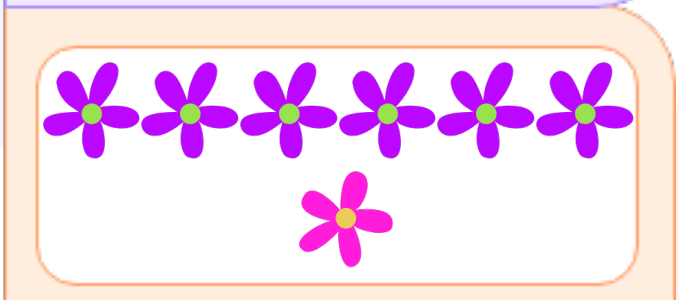

_____ + _____ = _____

Download the Curriculum-based **INFIQ** Digital Workbook from the App Store for **UNLIMITED QUESTIONS**

Add Single Digit Numbers - Addition Sentences Up To 10

Name _____ Date _____

How many planets?

Count the number of planets in each group and complete the addition sentence.

1

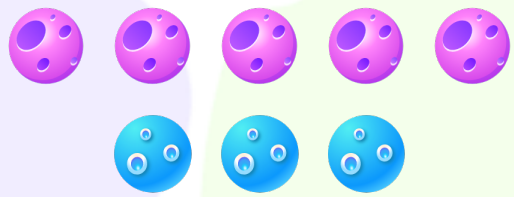

_____ + _____ = ☐

2

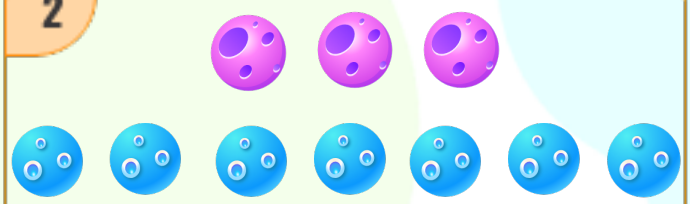

_____ + _____ = ☐

3

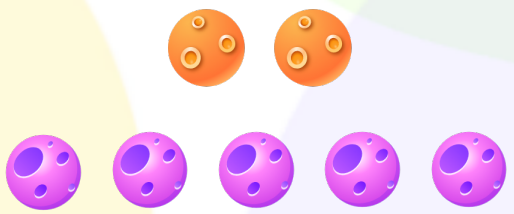

_____ + _____ = ☐

4

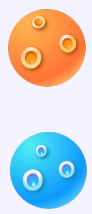

_____ + _____ = ☐

5

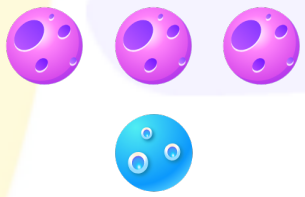

_____ + _____ = ☐

6

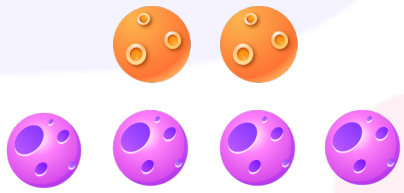

_____ + _____ = ☐

Download the Curriculum-based **INFIQ** Digital Workbook from the App Store for **UNLIMITED QUESTIONS**

www.infiq.education
INFINITE QUIZZES

Add Single Digit Numbers - Addition Sentences Up To 10

Name _____ Date _____

How many suns?

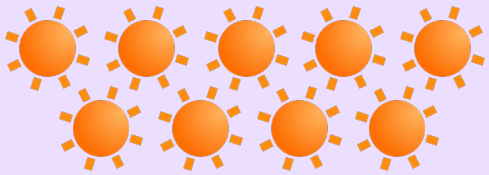

(Count the number of suns in each group and complete the addition sentence)

+ 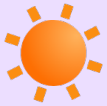

____+____=____

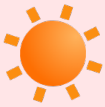

+ 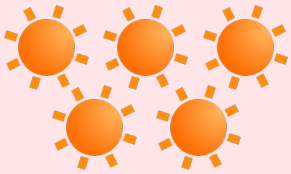

____+____=____

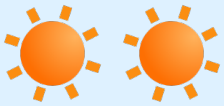

+ 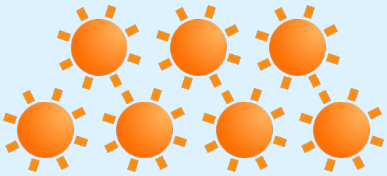

____+____=____

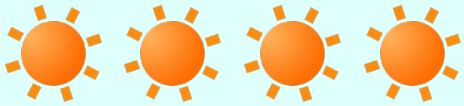

+ 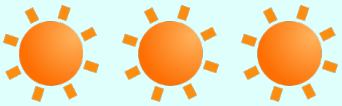

____+____=____

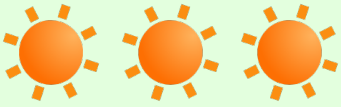

+ 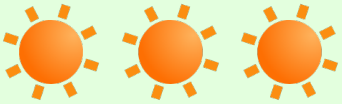

____+____=____

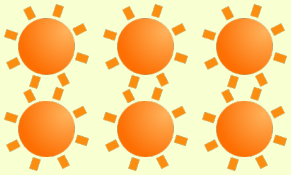

+ 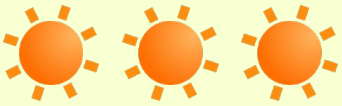

____+____=____

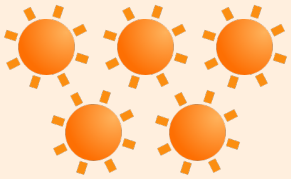

+ 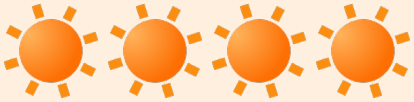

____+____=____

Download the Curriculum-based **INFIQ** Digital Workbook from the App Store for **UNLIMITED QUESTIONS**

www.infiq.education

INFINITE QUIZZES

Add Single Digit Numbers - Addition Sentences Up To 10

Name _____ Date _____

Complete the addition sentence

Count the number of stars in each group and complete the addition sentence.

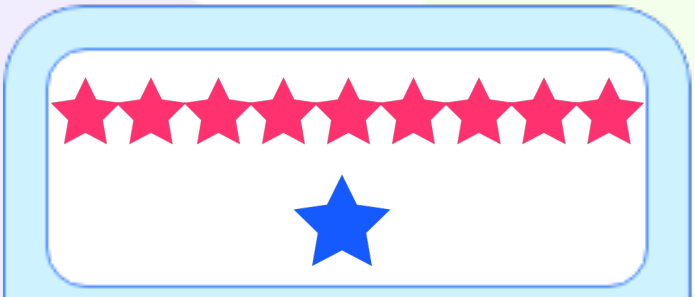

_____ + _____ = _____

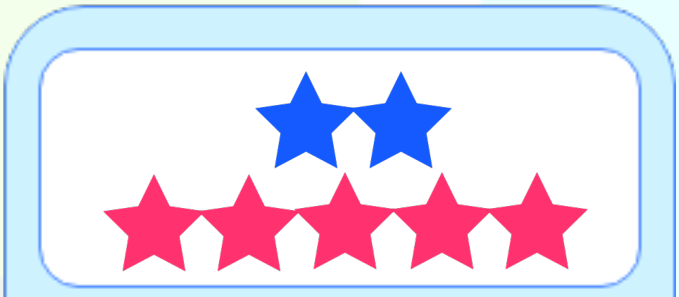

_____ + _____ = _____

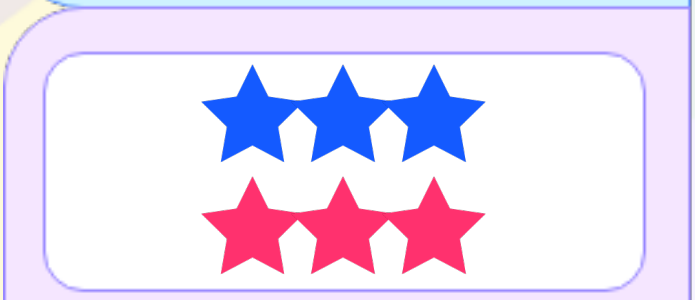

_____ + _____ = _____

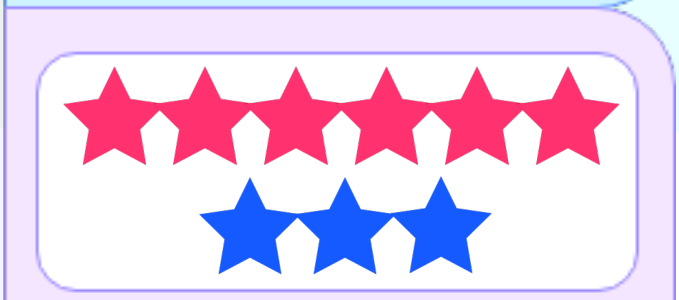

_____ + _____ = _____

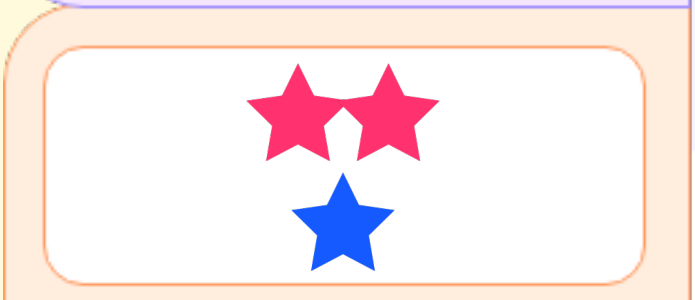

_____ + _____ = _____

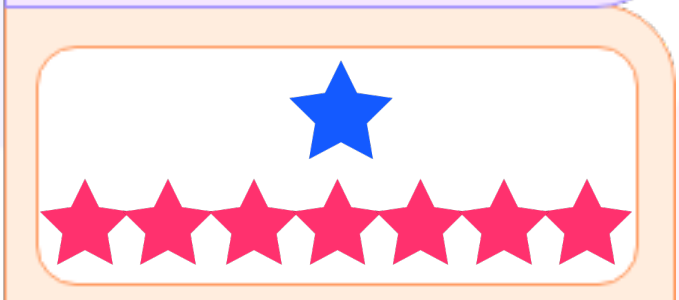

_____ + _____ = _____

Download the Curriculum-based **INFIQ** Digital Workbook from the App Store for **UNLIMITED QUESTIONS**

Add Single Digit Numbers - Addition Sentences Up To 10

Name _____ Date _____

How many trees?

Count the number of trees in each group and complete the addition sentence.

1

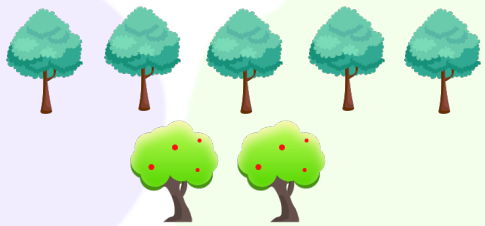

_____ + _____ = ☐

2

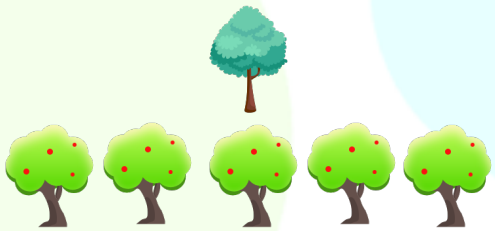

_____ + _____ = ☐

3

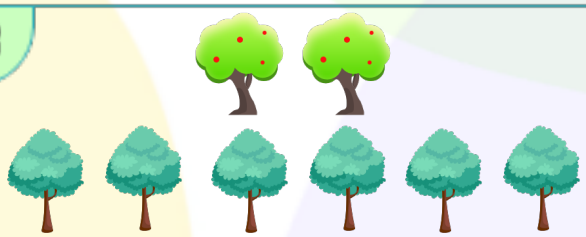

_____ + _____ = ☐

4

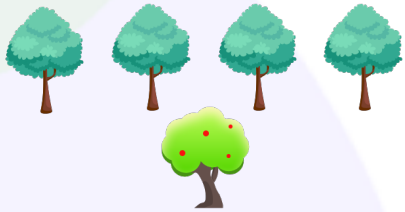

_____ + _____ = ☐

5

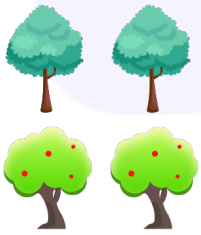

_____ + _____ = ☐

6

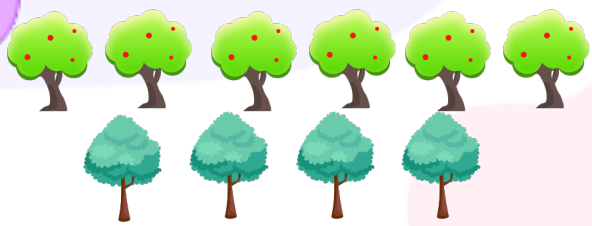

_____ + _____ = ☐

Download the Curriculum-based **INFIQ** Digital Workbook from the App Store for **UNLIMITED QUESTIONS**

www.infiq.education

INFINITE QUIZZES

Add Single Digit Numbers - Addition Sentences Up To 10

Name _____ Date _____

Complete the addition sentence

Count the number of balls in each group and complete the addition sentence.

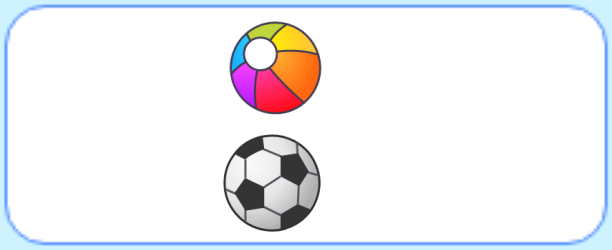

_____ + _____ = _____

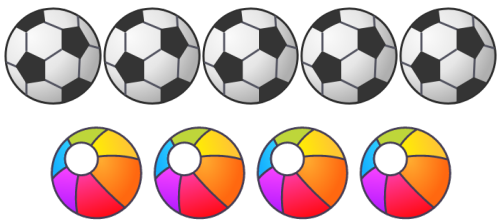

_____ + _____ = _____

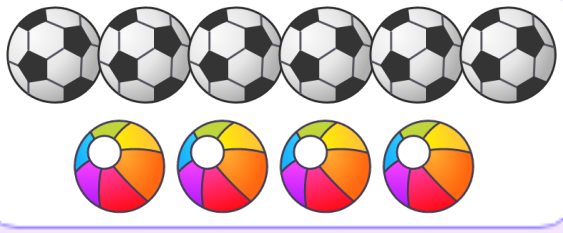

_____ + _____ = _____

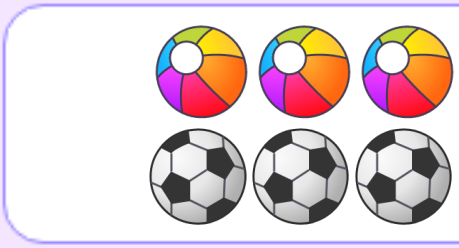

_____ + _____ = _____

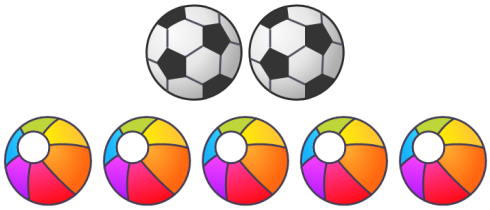

_____ + _____ = _____

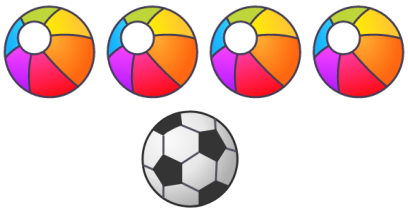

_____ + _____ = _____

Download the Curriculum-based **INFIQ** Digital Workbook from the App Store for **UNLIMITED QUESTIONS**