Addition & Subtraction - Find the Missing Number

Name _____ Date _____

Find the missing number and complete the equation.

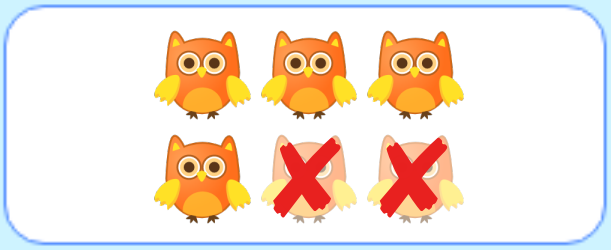

6 - ____ = 4

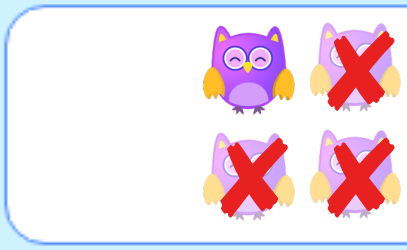

____ - 3 = 1

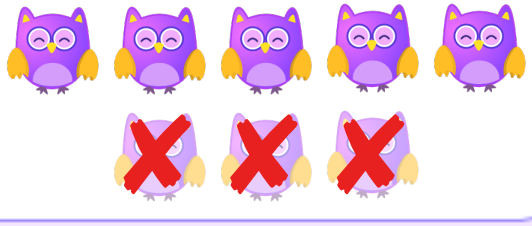

____ - 3 = 5

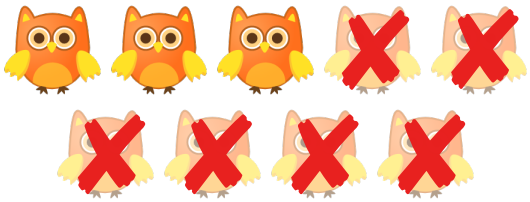

9 - ____ = 3

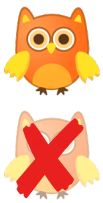

2 - ____ = 1

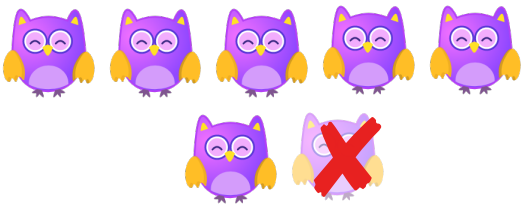

____ - 1 = 6

Download the Curriculum-based **INFIQ** Digital Workbook from the App Store for **UNLIMITED QUESTIONS**