Addition & Subtraction - Find the Missing Number

Name _____ Date _____

Find the missing number and complete the equation.

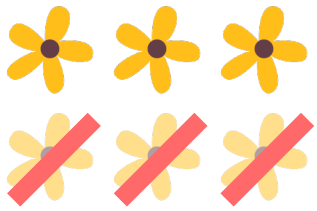

6 - ___ = 3

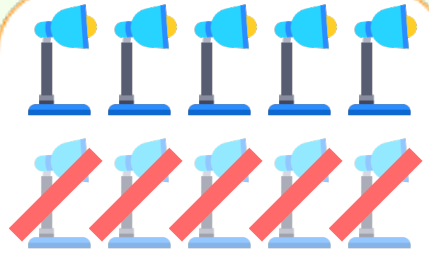

___ - 5 = 5

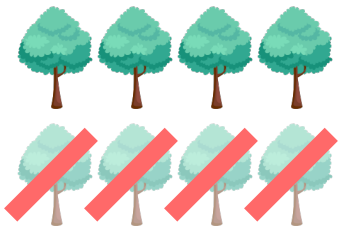

8 - ___ = 4

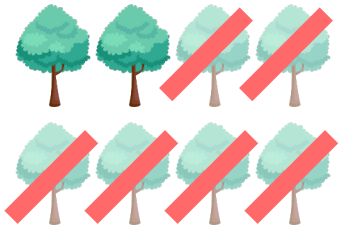

___ - 6 = 2

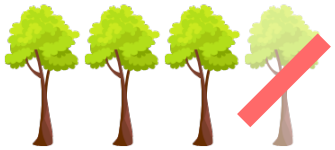

___ - 1 = 3

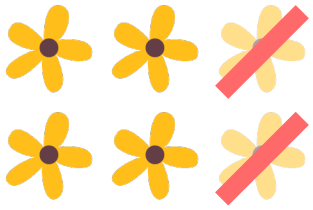

6 - ___ = 4

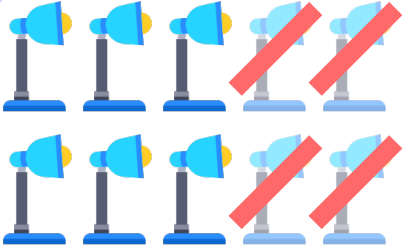

___ - 4 = 6

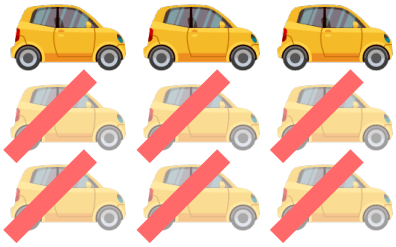

9 - ___ = 3

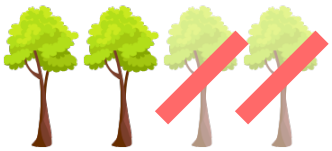

___ - 2 = 2

Download the Curriculum-based **INFIQ** Digital Workbook from the App Store for **UNLIMITED QUESTIONS**