Addition & Subtraction - Find the Missing Number

Name _____ Date _____

Find the missing number and complete the equation.

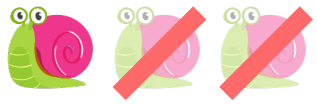

3 - ___ = 1

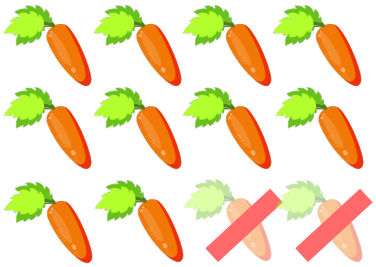

___ - 2 = 10

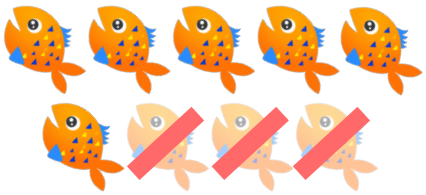

9 - ___ = 6

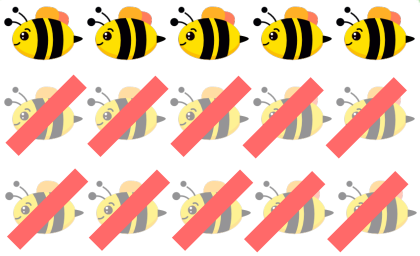

___ - 10 = 5

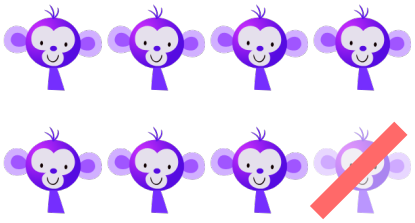

___ - 1 = 7

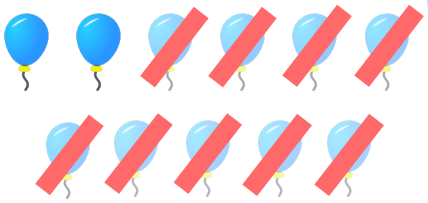

11 - ___ = 2

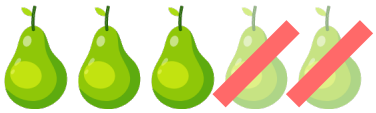

___ - 2 = 3

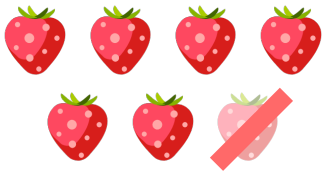

7 - ___ = 6

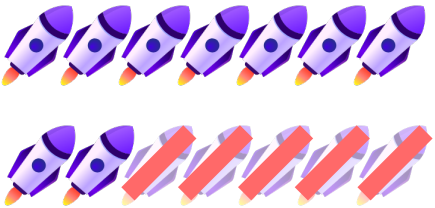

___ - 5 = 9

Download the Curriculum-based **INFIQ** Digital Workbook from the App Store for **UNLIMITED QUESTIONS**