Measurement - Measure The Length

Name _____ Date _____

Measure the length of the following rectangles (Count the number of cubes)

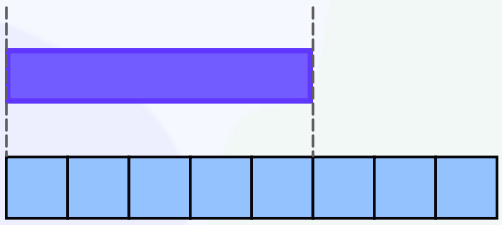

The rectangle is _____ cubes long

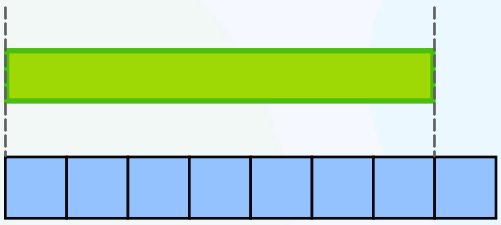

The rectangle is _____ cubes long

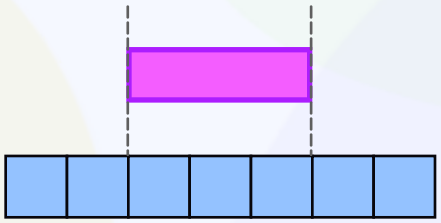

The rectangle is _____ cubes long

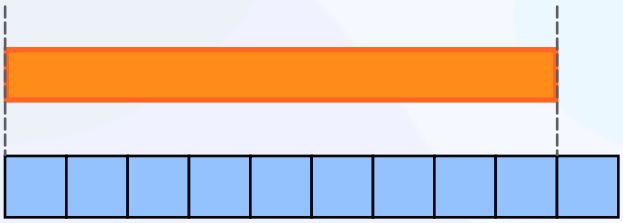

The rectangle is _____ cubes long

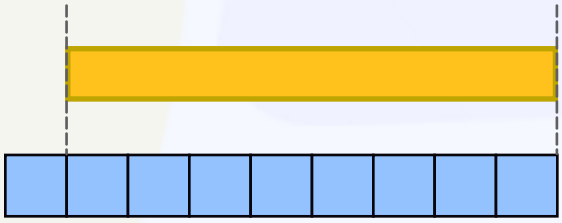

The rectangle is _____ cubes long

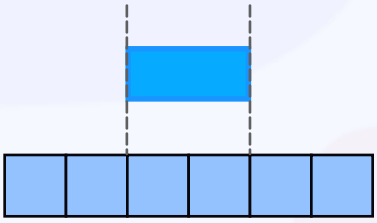

The rectangle is _____ cubes long

Download the Curriculum-based **INFIQ** Digital Workbook from the App Store for **UNLIMITED QUESTIONS**