Measurement - Order By Length

Name _____ Date _____

Circle the longer item in each group

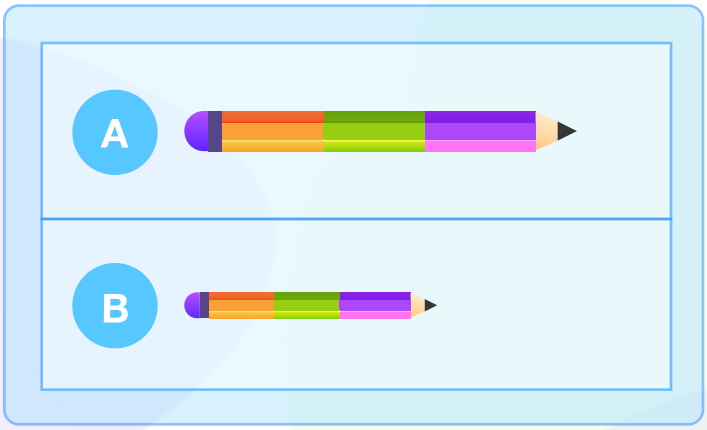

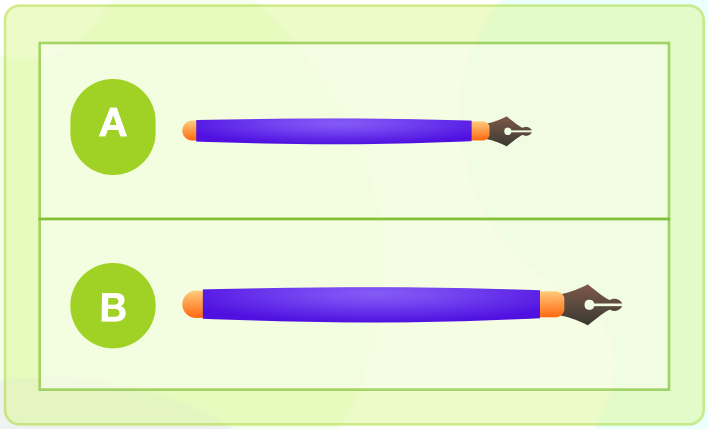

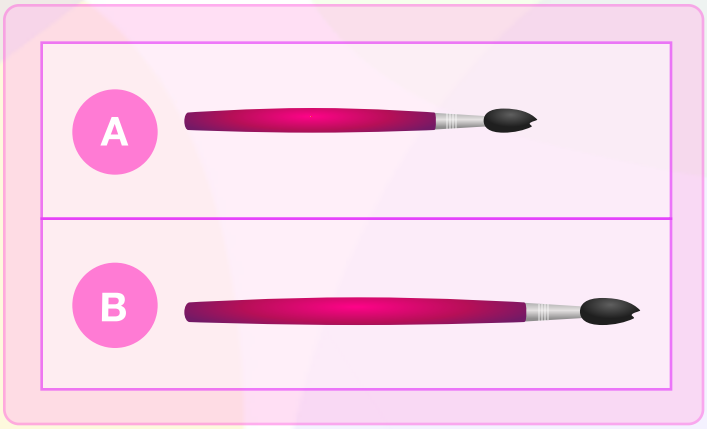

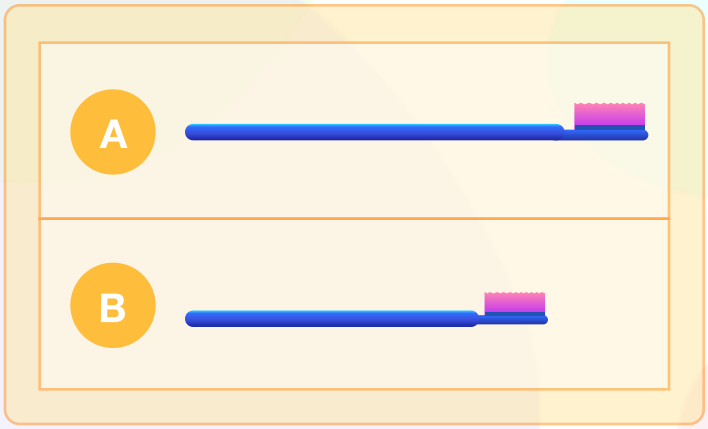

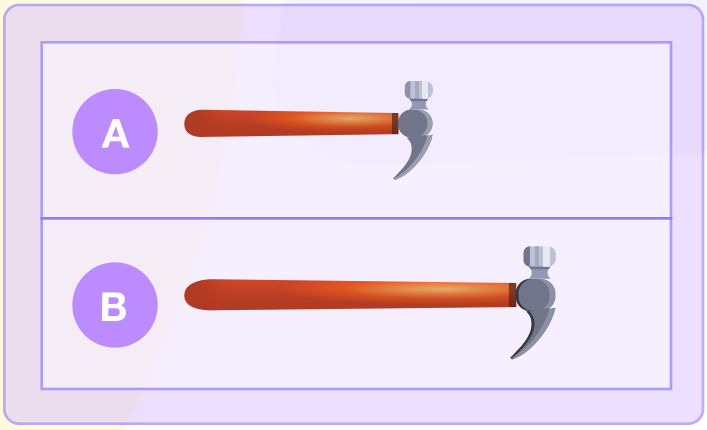

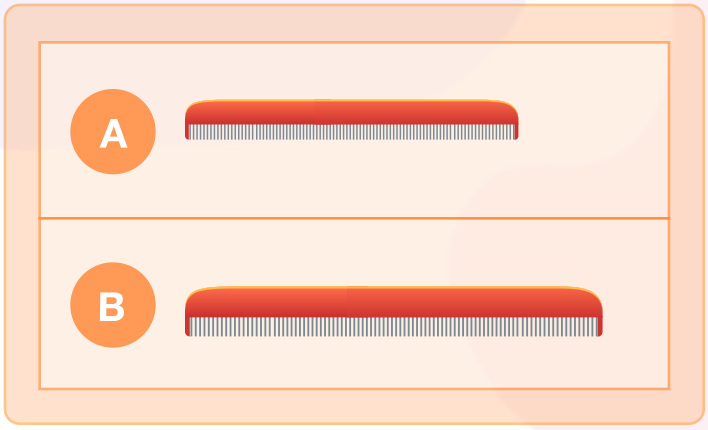

Download the Curriculum-based **INFIQ** Digital Workbook from the App Store for **UNLIMITED QUESTIONS**

www.infiq.education
INFINITE QUIZZES