Time - Analog Clock

Name _____ Date _____

Circle the correct answer.

Which clock shows the hour hand at "5"?

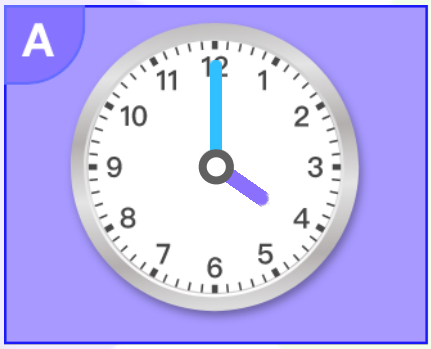

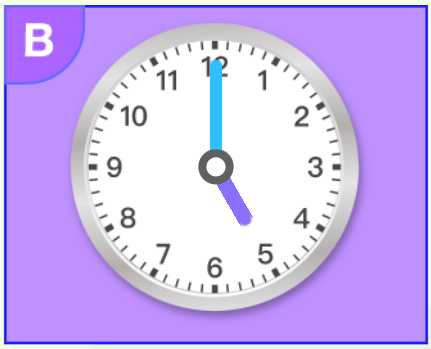

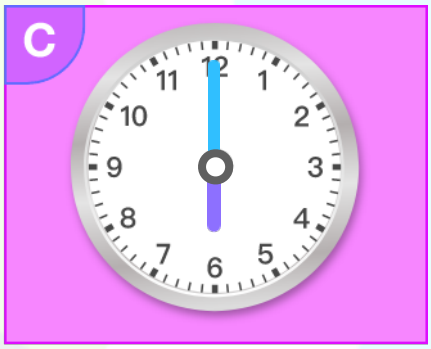

Which clock shows the hour hand at "2"?

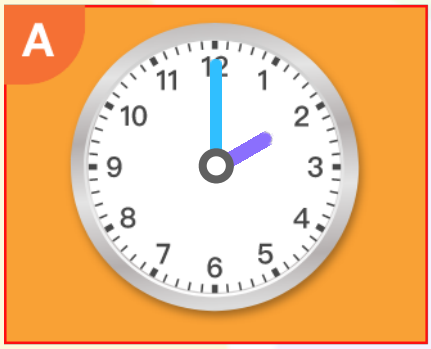

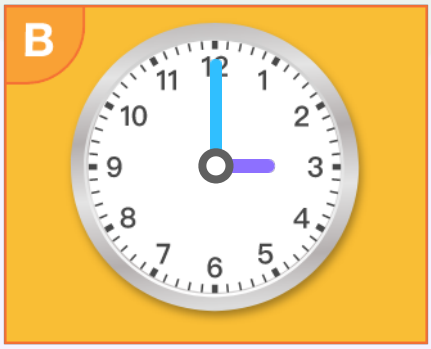

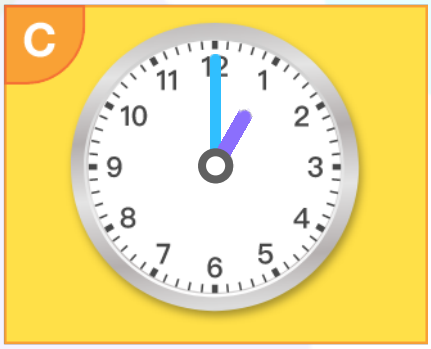

Which clock shows the hour hand at "11"?

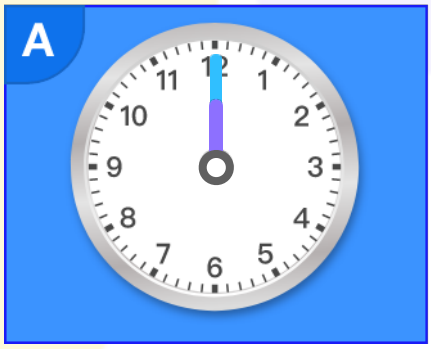

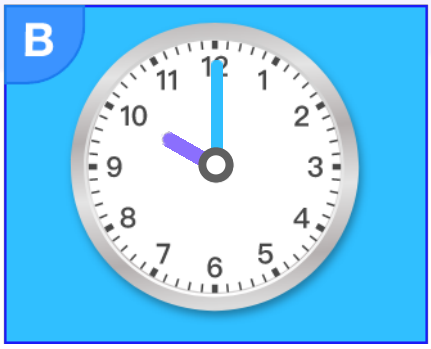

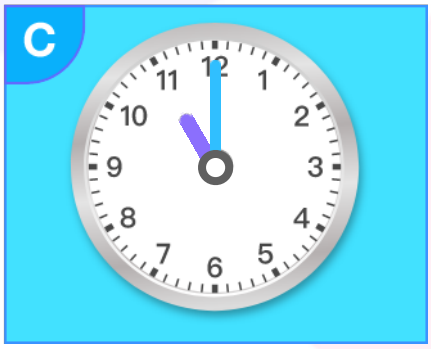

Download the Curriculum-based **INFIQ** Digital Workbook from the App Store for **UNLIMITED QUESTIONS**

www.infiq.education
INFINITE QUIZZES