Time - Tell Time to An Hour

Name _____ Date _____

Circle the correct answer.

Which clock shows "11:00"?

A

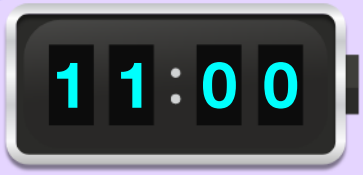

B

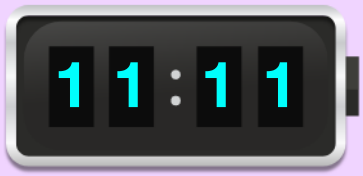

C

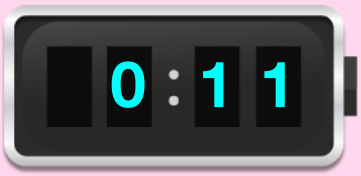

Which clock shows "Six o'clock"?

A

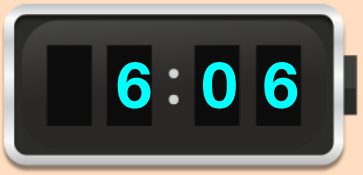

B

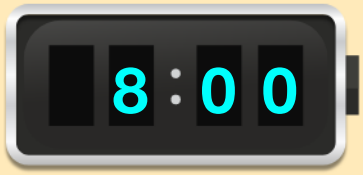

C

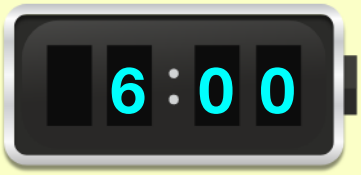

Which clock shows "Three o'clock"?

A

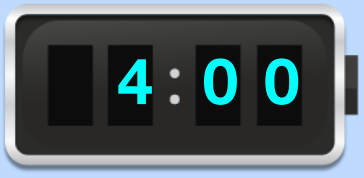

B

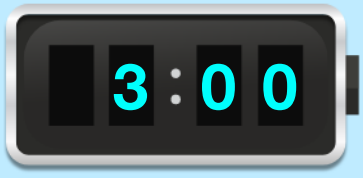

C

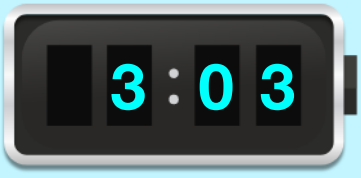

Download the Curriculum-based **INFIQ** Digital Workbook from the App Store for **UNLIMITED QUESTIONS**

www.infiq.education
INFINITE QUIZZES