Time - Tell Time to Half Hour

Name _____ Date _____

Circle the correct answer.

Which clock shows "Half past Three"?

A

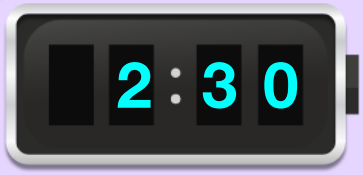

B

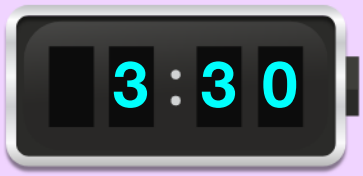

C

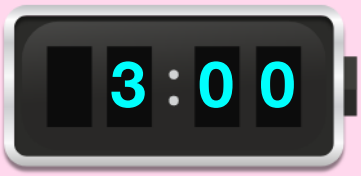

Which clock shows "Half past Six"?

A

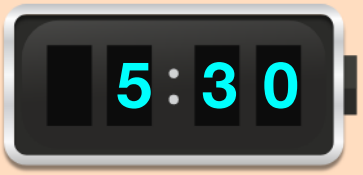

B

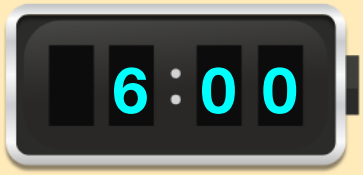

C

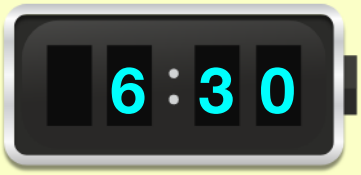

Which clock shows "Half past Twelve"?

A

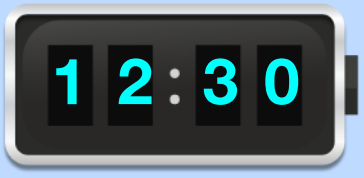

B

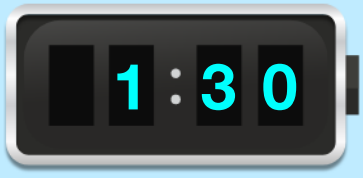

C

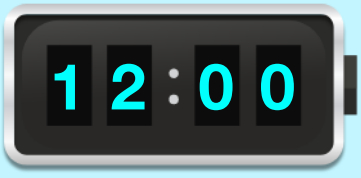

Download the Curriculum-based **INFIQ** Digital Workbook from the App Store for **UNLIMITED QUESTIONS**

www.infiq.education
INFINITE QUIZZES