Time - Tell Time to Half Hour

Name _____ Date _____

Circle the correct answer.

Which clock shows "Half past Ten"?

A

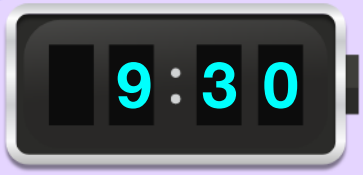

B

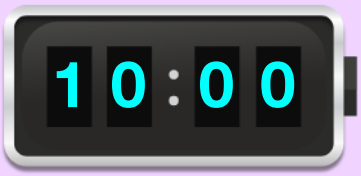

C

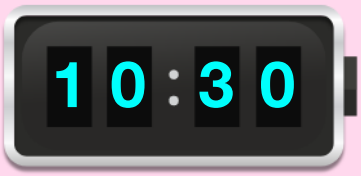

Which clock shows "Half past Two"?

A

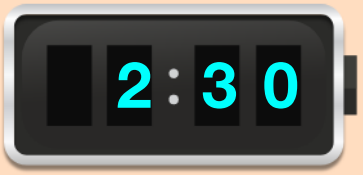

B

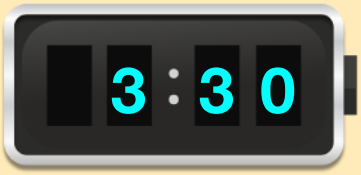

C

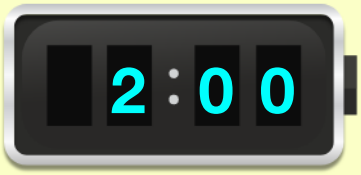

Which clock shows "Half past Seven"?

A

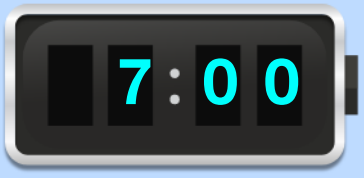

B

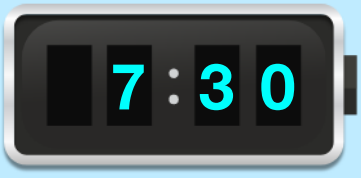

C

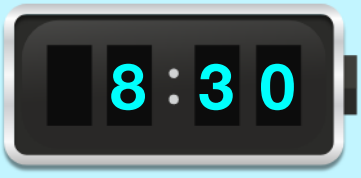

Download the Curriculum-based **INFIQ** Digital Workbook from the App Store for **UNLIMITED QUESTIONS**