Geometry - Identify Shapes

Name _____ Date _____

Identify the shapes below (Circle the correct answer)

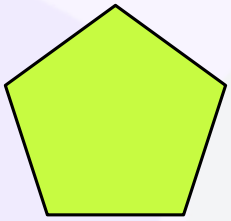

A	Pentagon
B	Hexagon
C	Rectangle

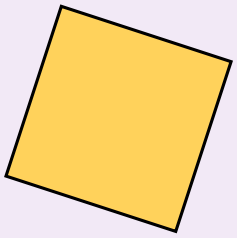

A	Pentagon
B	Triangle
C	Square

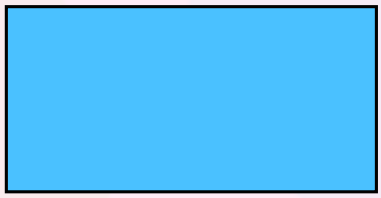

A	Hexagon
B	Rectangle
C	Triangle

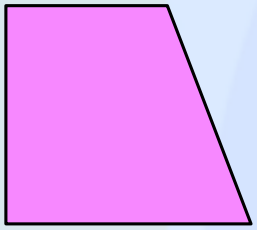

A	Triangle
B	Trapezoid
C	Pentagon

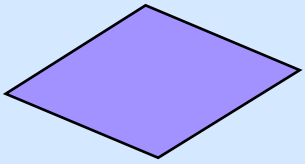

A	Rectangle
B	Trapezoid
C	Rhombus

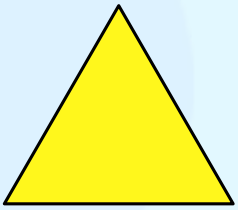

A	Triangle
B	Rectangle
C	Circle

Download the Curriculum-based **INFIQ** Digital Workbook from the App Store for **UNLIMITED QUESTIONS**