Fun With Math

Complete by finding the value of each symbol

16	÷		=	2	
	÷		=	?	
3	x		=		

	= ____
	= ____

	÷	7	=		
	÷	3	=	3	
	÷		=	?	

	= ____
	= ____

Answer Key

Complete by finding the value of each symbol

16	÷	8	=	2	
24	÷	8	=	3	
3	x	8	=	24	

	=	8
	=	24

63	÷	7	=	9	
9	÷	3	=	3	
63	÷	9	=	7	

	=	63
	=	9