Fun With Math

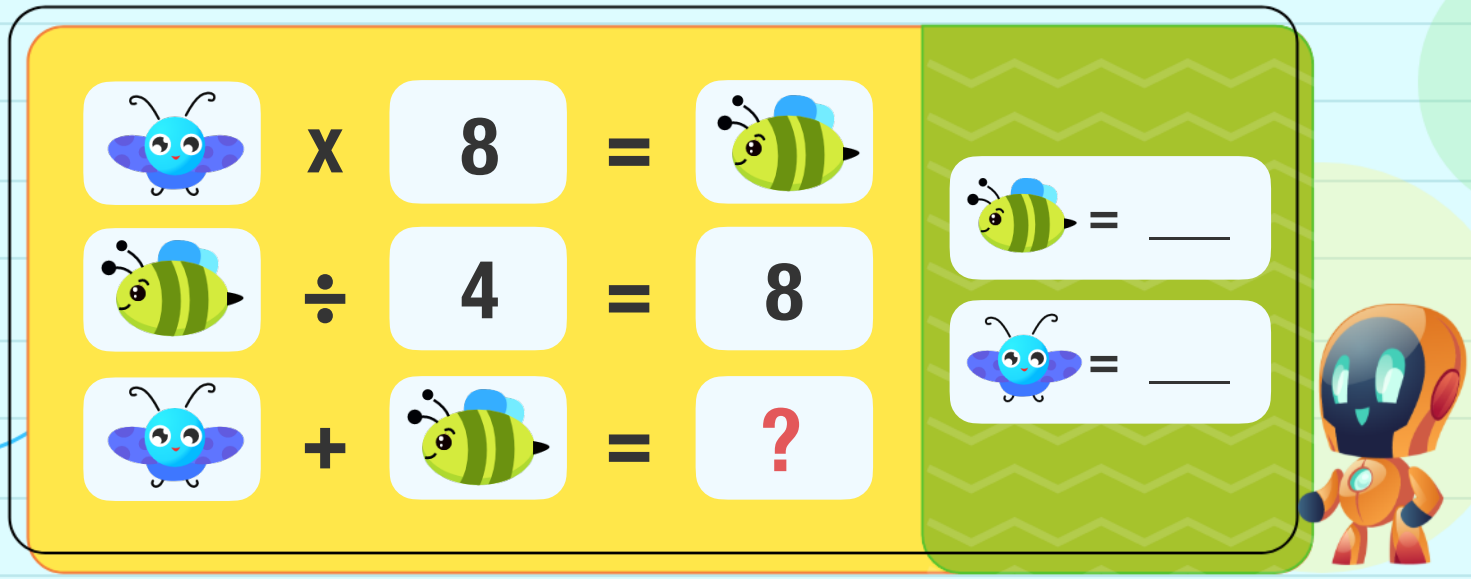

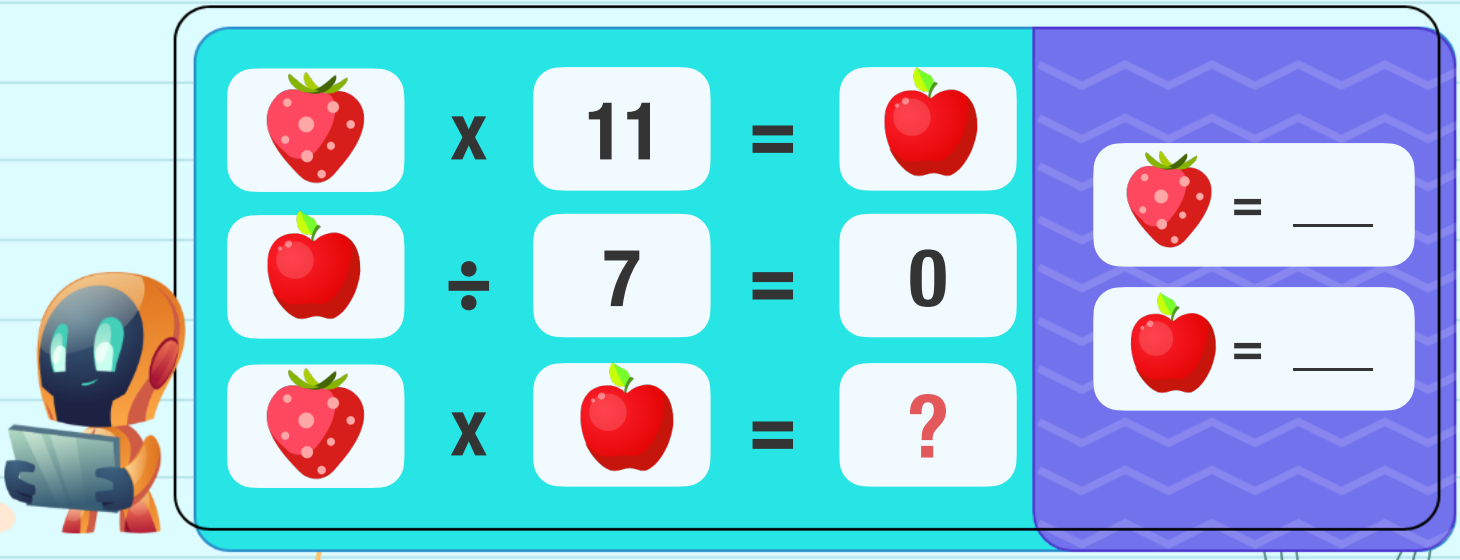

Complete by finding the value of each symbol

Answer Key

Complete by finding the value of each symbol

4	x	8	=	32
32	÷	4	=	8
4	+	32	=	36

= 32

= 4

0	x	11	=	0
0	÷	7	=	0
0	x	0	=	0

= 0

= 0