Fun With Math

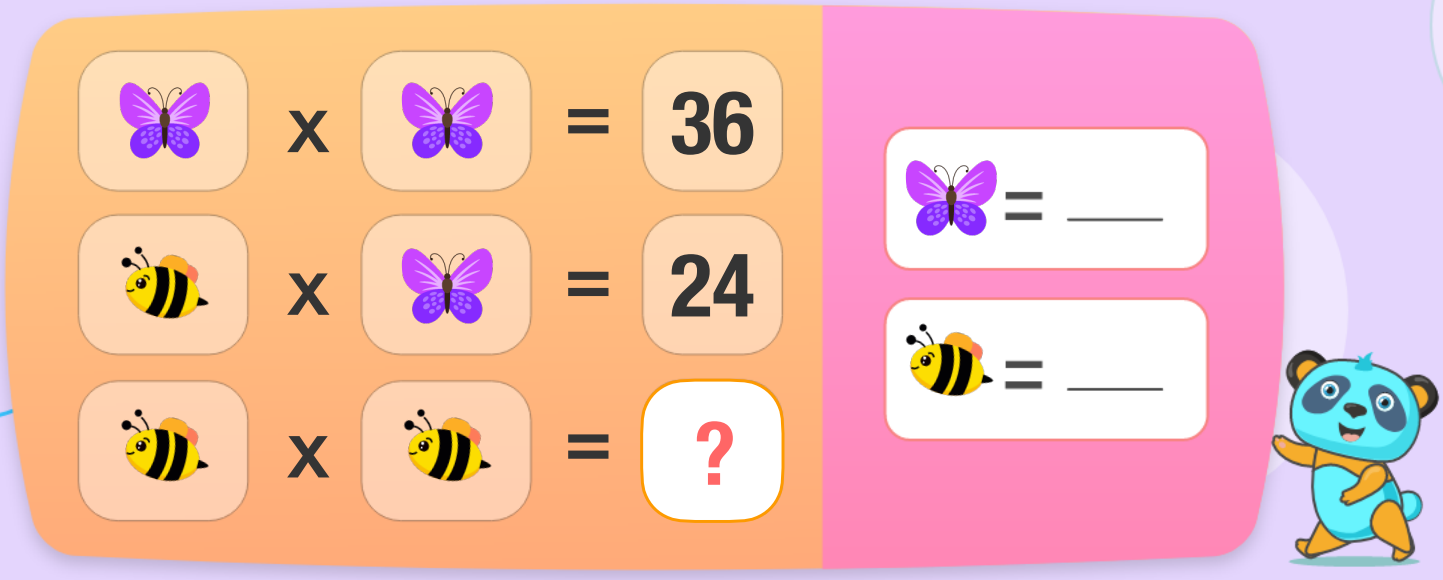

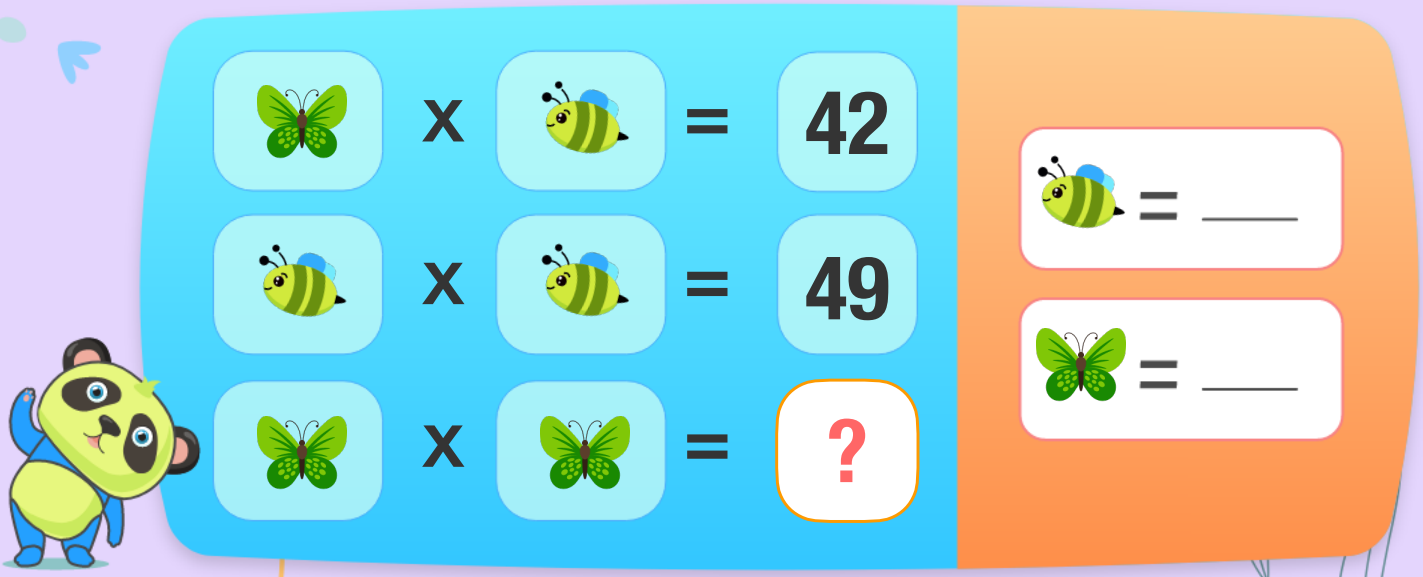

Complete by finding the value of each symbol

Answer Key

Complete by finding the value of each symbol

6 x 6 = 36

4 x 6 = 24

4 x 4 = 16

= 6

= 4

6 x 7 = 42

7 x 7 = 49

6 x 6 = 36

= 7

= 6