Fun With Math

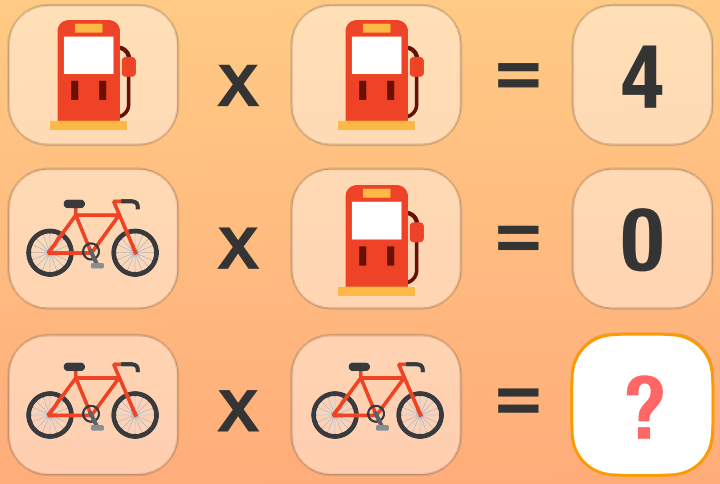

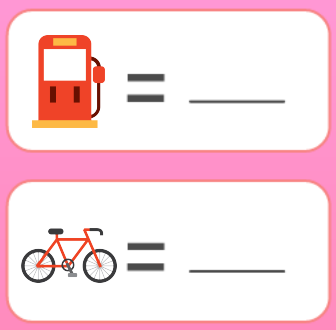

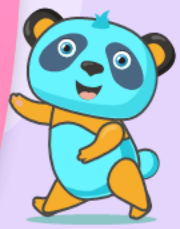

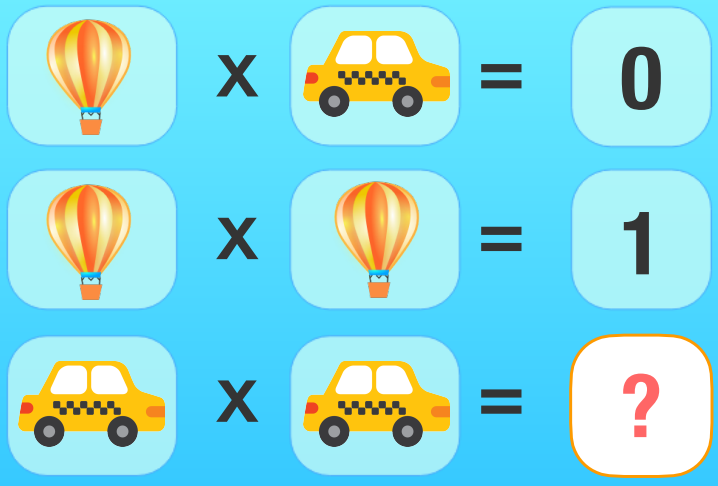

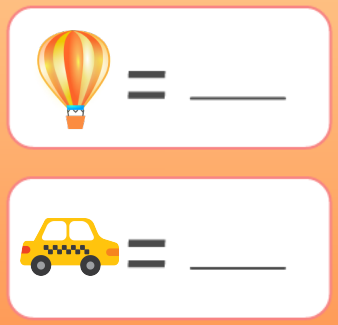

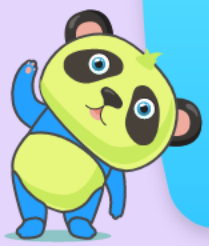

Complete by finding the value of each symbol

Answer Key

Complete by finding the value of each symbol

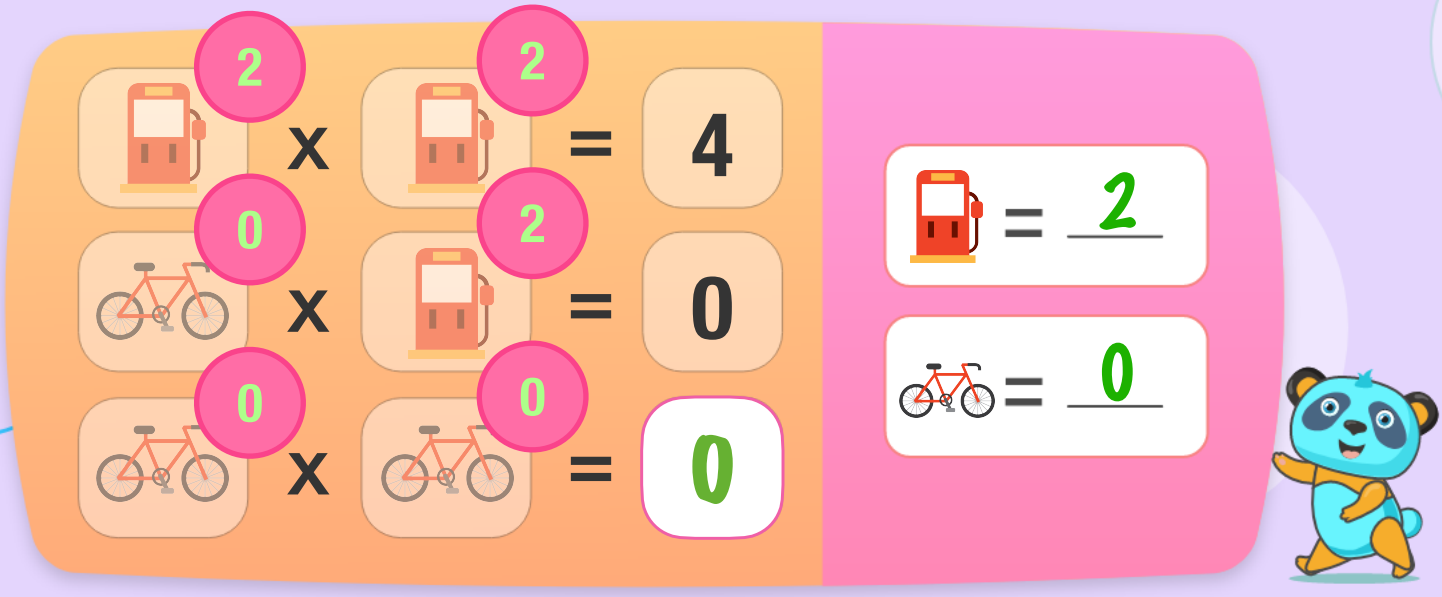

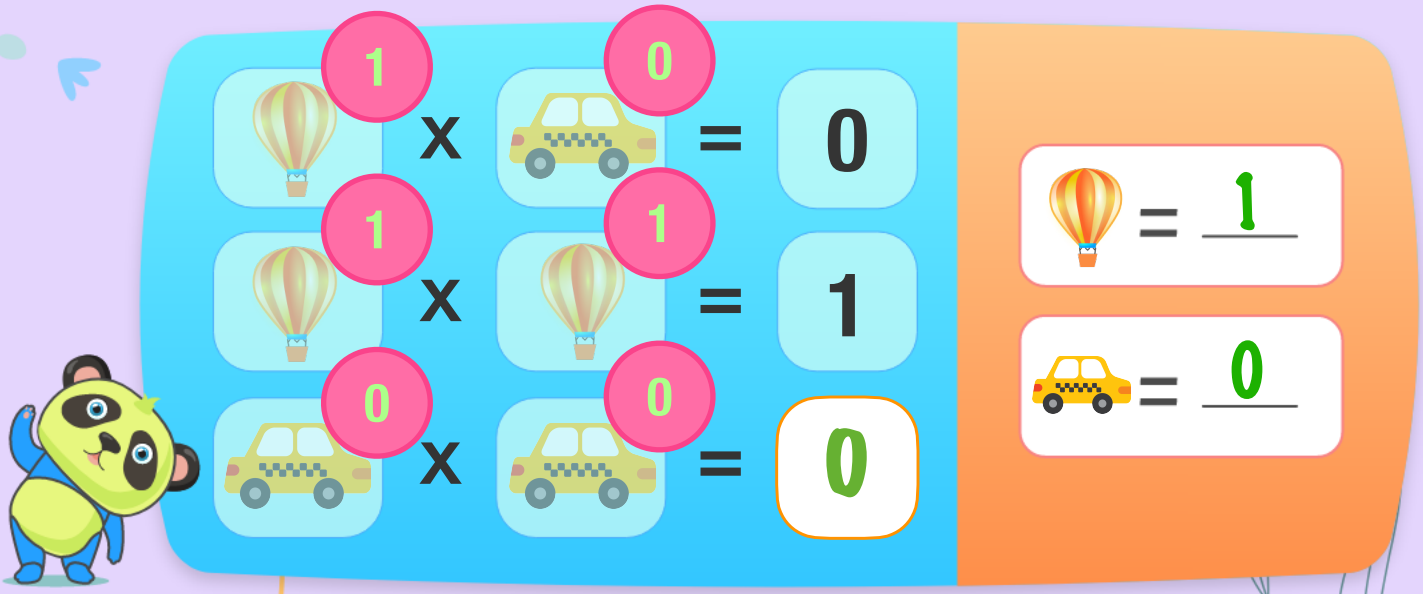