Balance the tiles

Instruction: Switch one tile from A to B and another from B to A and make the sum of the tiles equal for both A and B. Write your final answer on the tiles.

Make the sum equal for both A and B

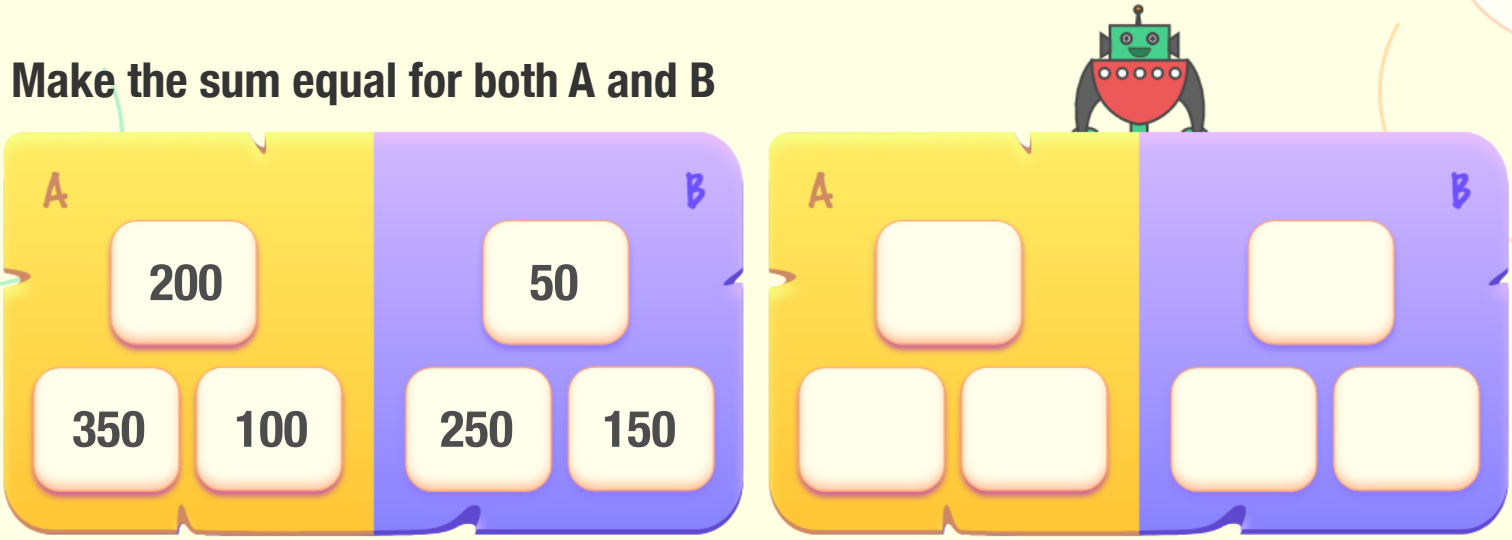

Make the sum equal for both A and B

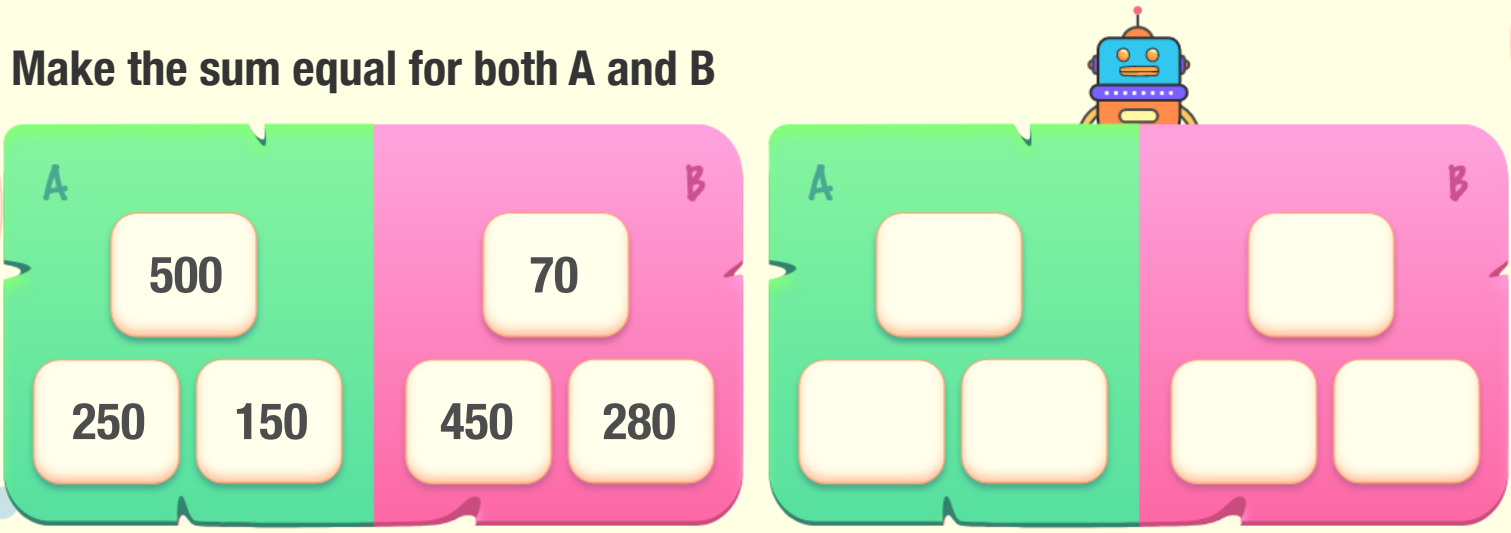

Answer Key

Balance the tiles

Instruction: Switch one tile from A to B and another from B to A and make the sum of the tiles equal for both A and B. Write your final answer on the tiles.

Make the sum equal for both A and B

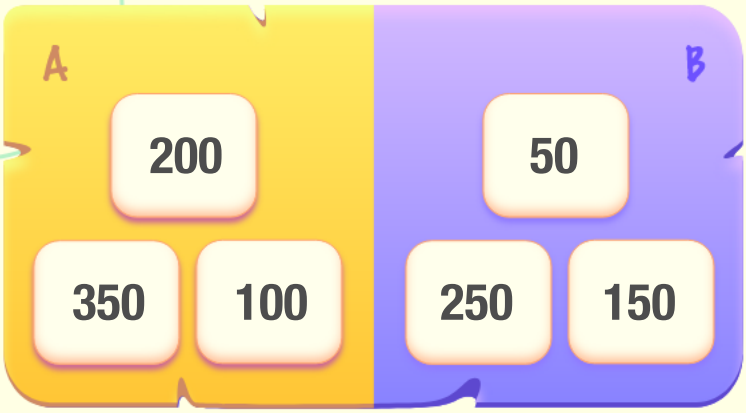

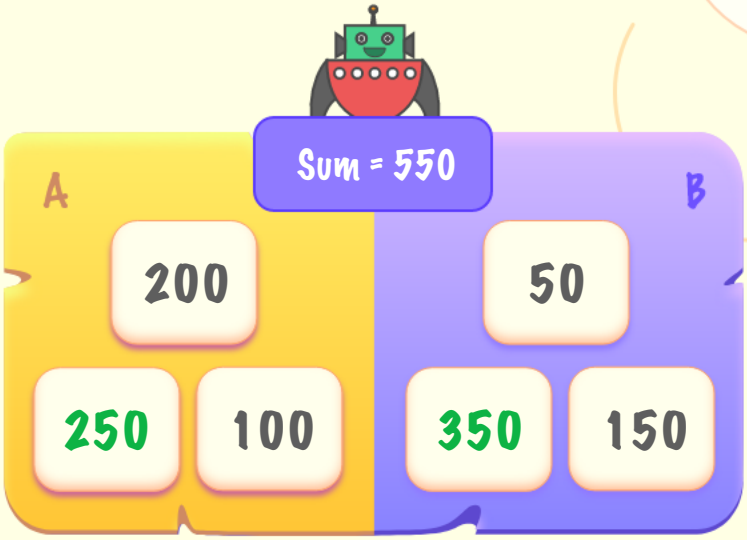

Make the sum equal for both A and B

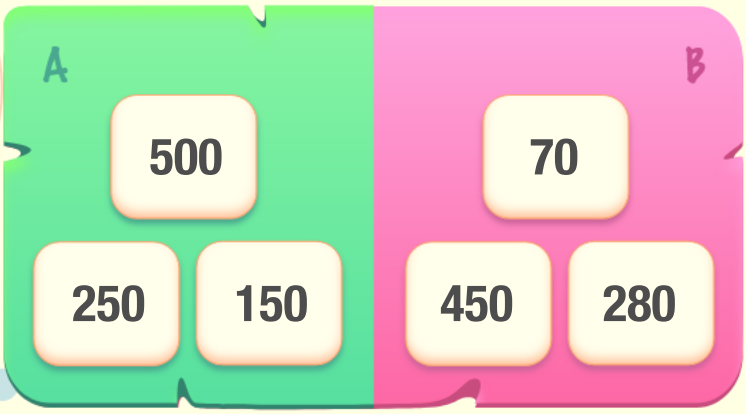

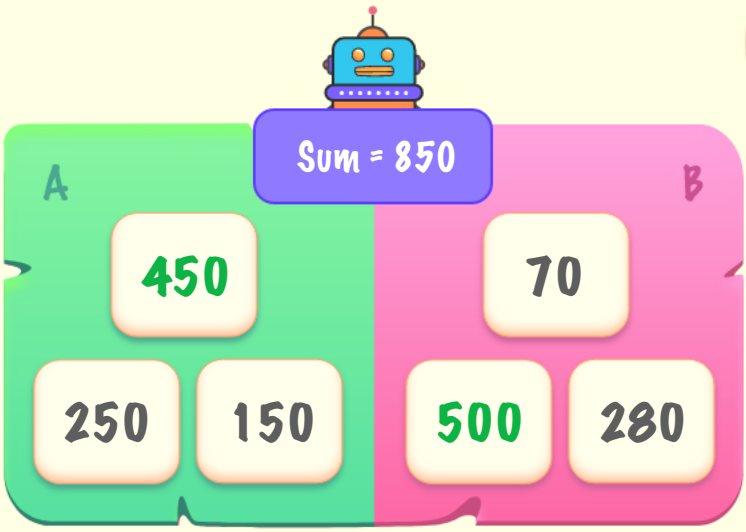