Fun With Math

Find the value of each symbol and complete the multiplication table

0	?	?	
?	80	?	
48	?	36	

= _____

= _____

= _____

= _____

?	14	?	
3	?	7	
?	4	?	

= _____

= _____

= _____

= _____

Answer Key

Find the value of each symbol and complete the multiplication table

	0	0	0
	64	80	48
	48	60	36

= 0

= 8

= 6

= 10

	21	14	49
	3	2	7
	6	4	14

= 7

= 2

= 1

= 3