Fun With Math

Find the value of each symbol and complete the multiplication table

	?	?	3
	?	?	1
	60	100	?

= _____

= _____

= _____

= _____

	?	?	?
	18	12	?
	81	?	45

= _____

= _____

= _____

= _____

Answer Key

Find the value of each symbol and complete the multiplication table

	18	30	3
	6	10	1
	60	100	10

= 3

= 1

= 6

= 10

	45	30	25
	18	12	10
	81	54	45

= 2

= 5

= 6

= 9