Fun with Math

Balance the tiles

Instruction: Switch one tile from A to B and another from B to A and make the product of the tiles equal for both A and B. Write your final answer on the tiles.

Make the product equal for both A and B

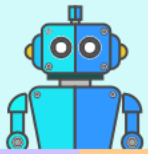

A			B		
10	X	5	16	X	8

A			B		
	X			X	

Make the product equal for both A and B

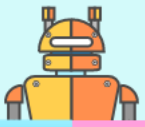

A			B		
10	X	5	6	X	3

A			B		
	X			X	

Answer Key

Balance the tiles

Instruction: Switch one tile from A to B and another from B to A and make the product of the tiles equal for both A and B. Write your final answer on the tiles.

Make the product equal for both A and B

A			B		
10	X	5	16	X	8

Product = 80

A			B		
10	X	8	16	X	5

Make the product equal for both A and B

A			B		
10	X	5	6	X	3

Product = 30

A			B		
6	X	5	10	X	3