Fun With Math

Balance the tiles

Instruction: Switch one tile from A to B and another from B to A and make the product of the tiles equal for both A and B. Write your final answer on the tiles.

Make the product equal for both A and B

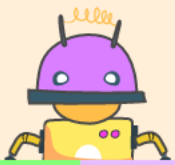

A			B		
7	X	3	6	X	14

A			B		
	X			X	

Make the product equal for both A and B

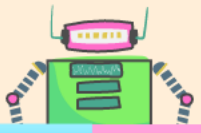

A			B		
15	X	3	25	X	5

A			B		
	X			X	

Answer Key

Balance the tiles

Instruction: Switch one tile from A to B and another from B to A and make the product of the tiles equal for both A and B. Write your final answer on the tiles.

Make the product equal for both A and B

A		B	
7	X	3	
6	X	14	

Product = 42

A		B	
7	X	6	
3	X	14	

Make the product equal for both A and B

A		B	
15	X	3	
25	X	5	

Product = 75

A		B	
15	X	5	
25	X	3	